Sıralı Vagonlar

- Verilen sayıları küçükten büyüğe sıralayarak vagonlara yazalım.

~~7~~ 19 11 20 15 ~~6~~ 9

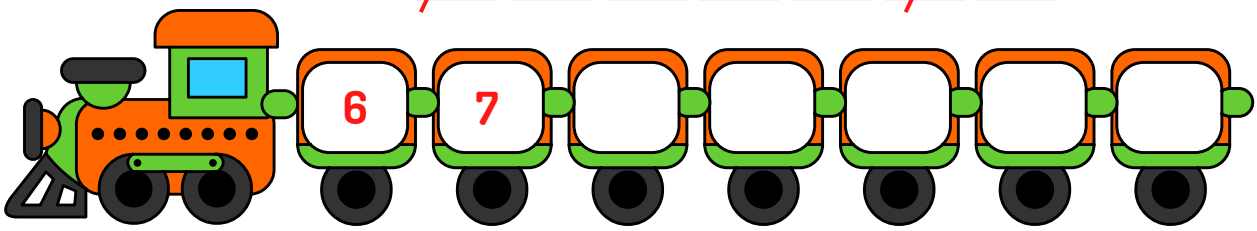

18 7 6 13 19 11 13

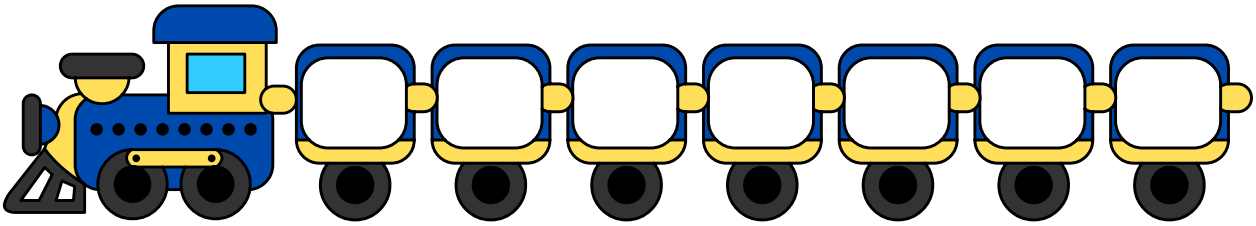

15 7 10 14 11 10 18

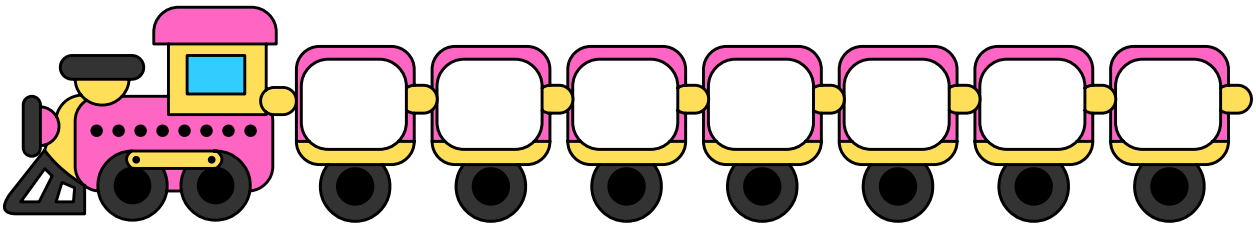

9 5 19 2 13 14 17

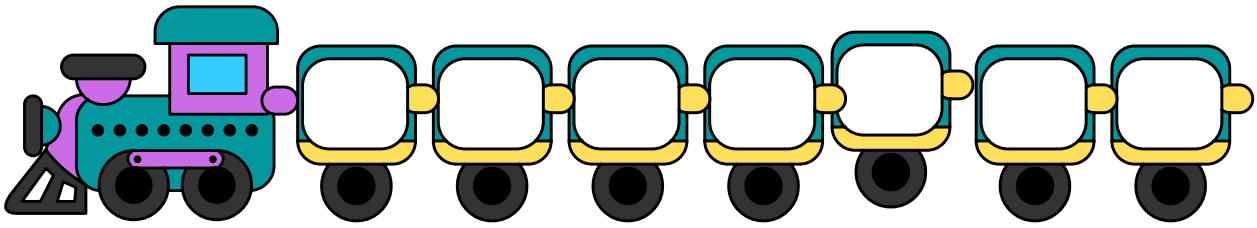

SAYILARI SIRALAMA

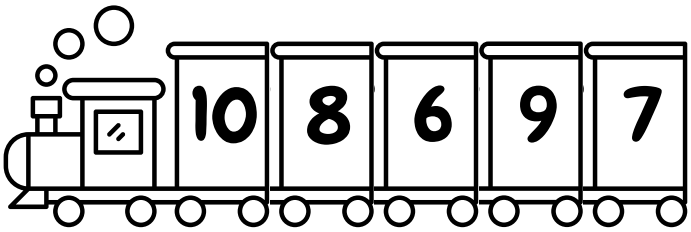

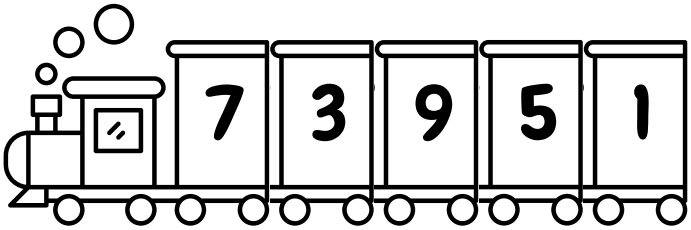

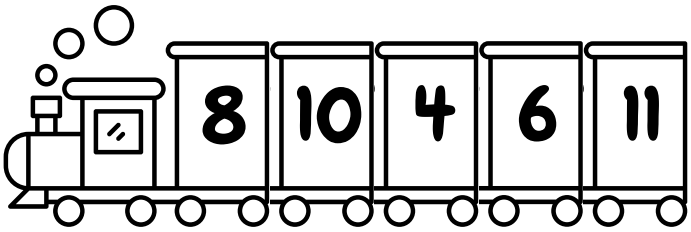

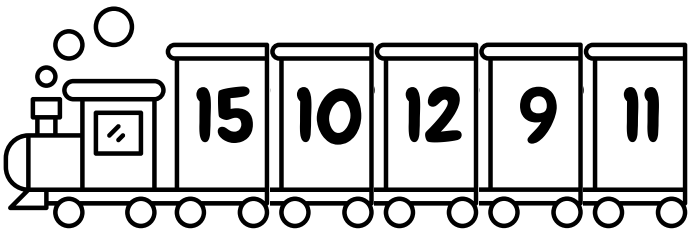

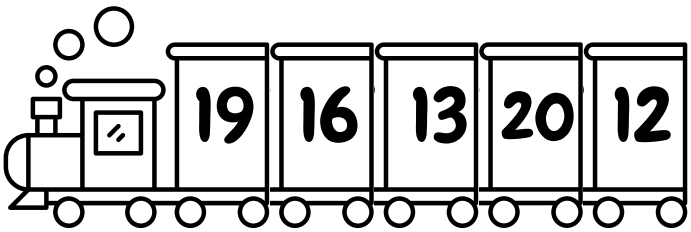

Vagonlar içerisinde verilen sayıları sıralayalım.
En küçük sayının olduğu vagonu boyayalım.

esra_ogretmenimm

SAYILARI SIRALAMA

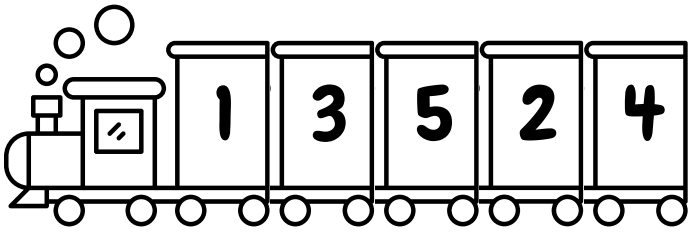

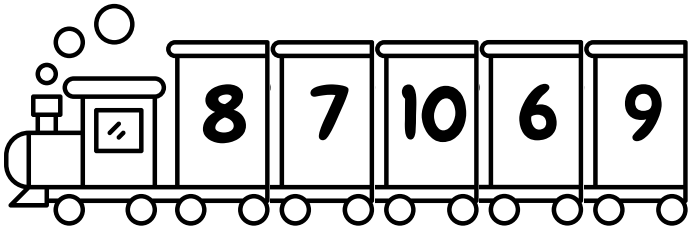

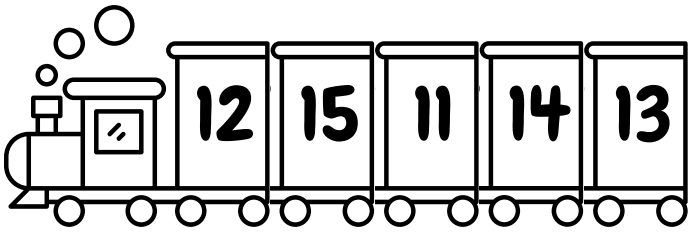

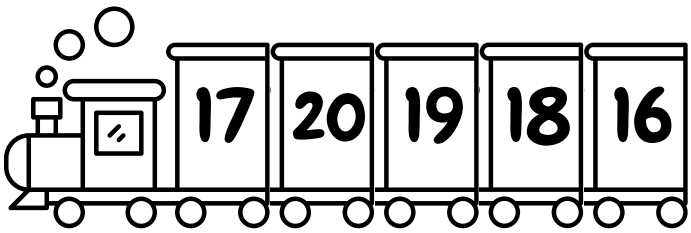

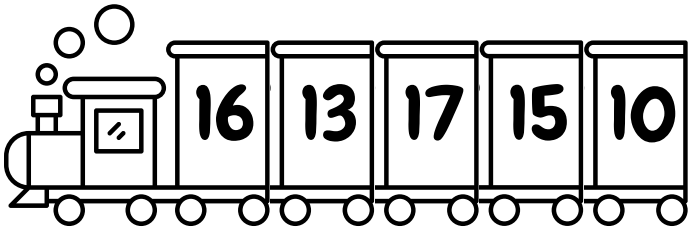

Vagonlar içerisinde verilen sayıları sıralayalım.
En büyük sayının olduğu vagonu boyayalım.

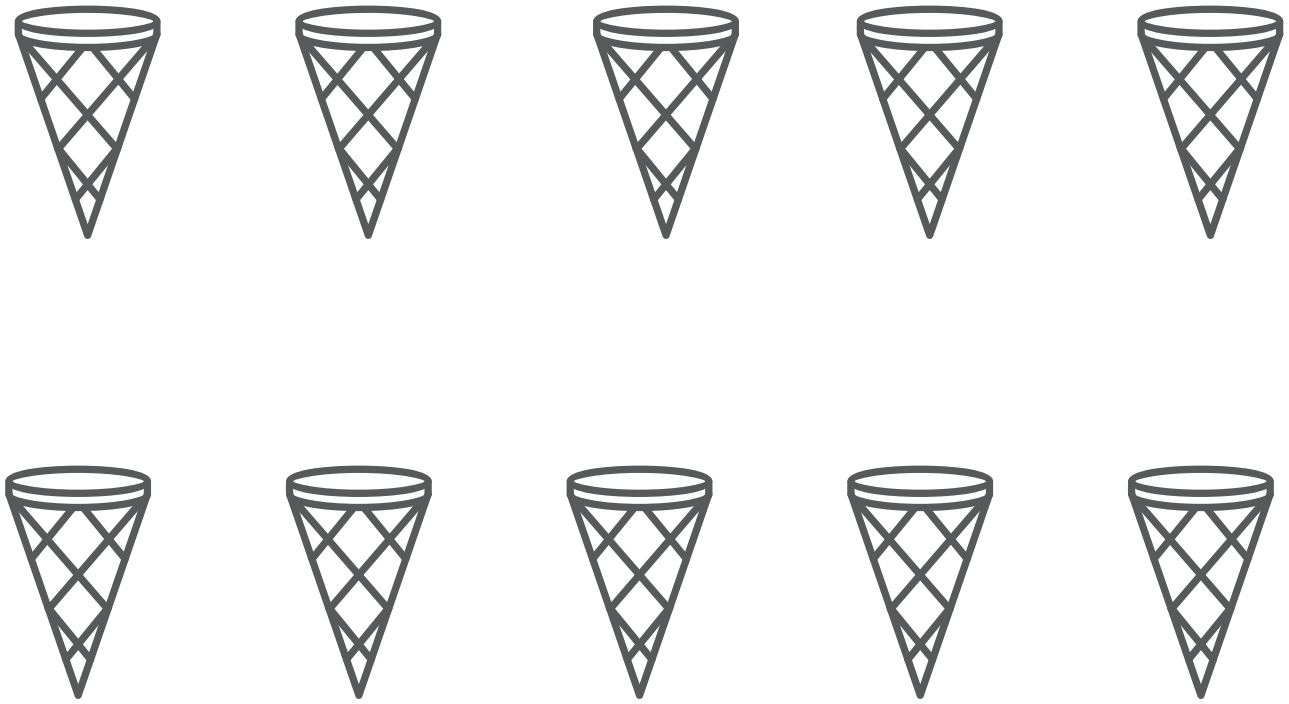

DONDURMALARDAKİ SAYILARIN ÜZERİNDEN GEÇELİM. DONDURMALARI ÇİZGİLERİNDEN KESEREK SIRASIYLA KÜLAHLARA YAPIŞTIRALIM.

7	4	8	2	6
5	9	1	10	3

@esra_ogretmenimm

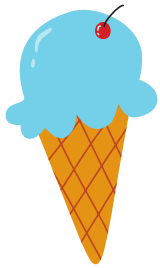

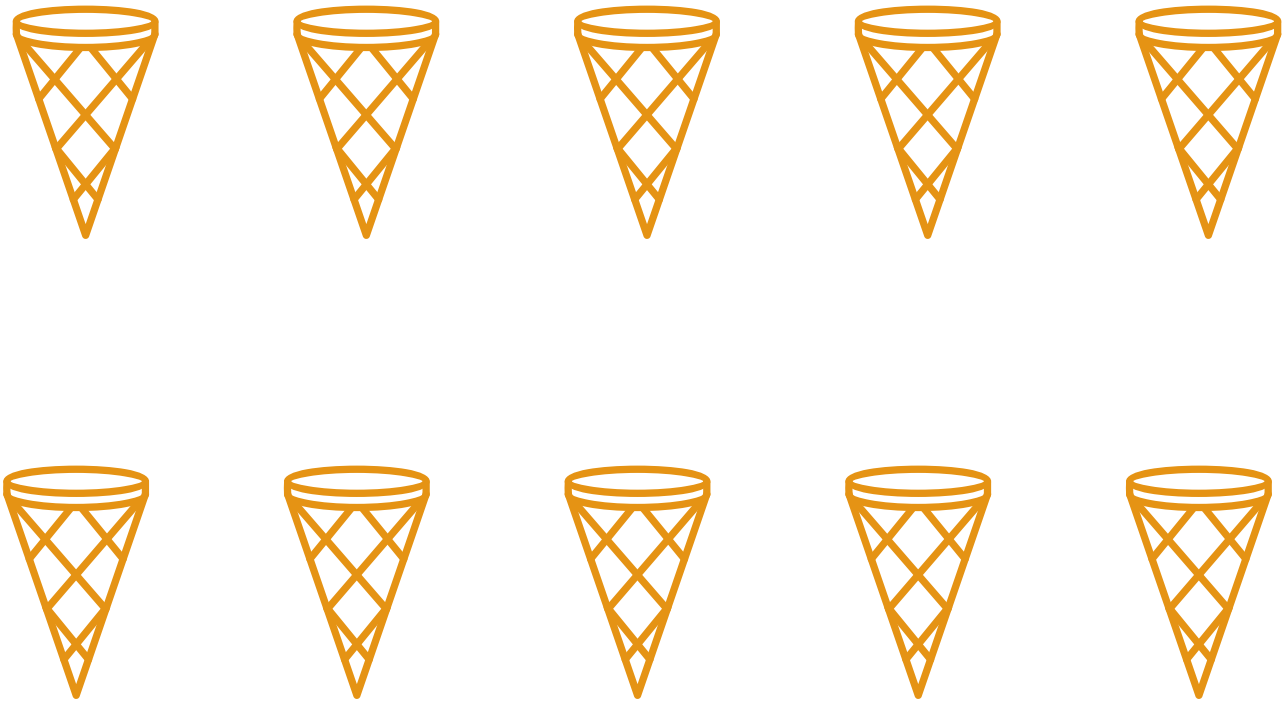

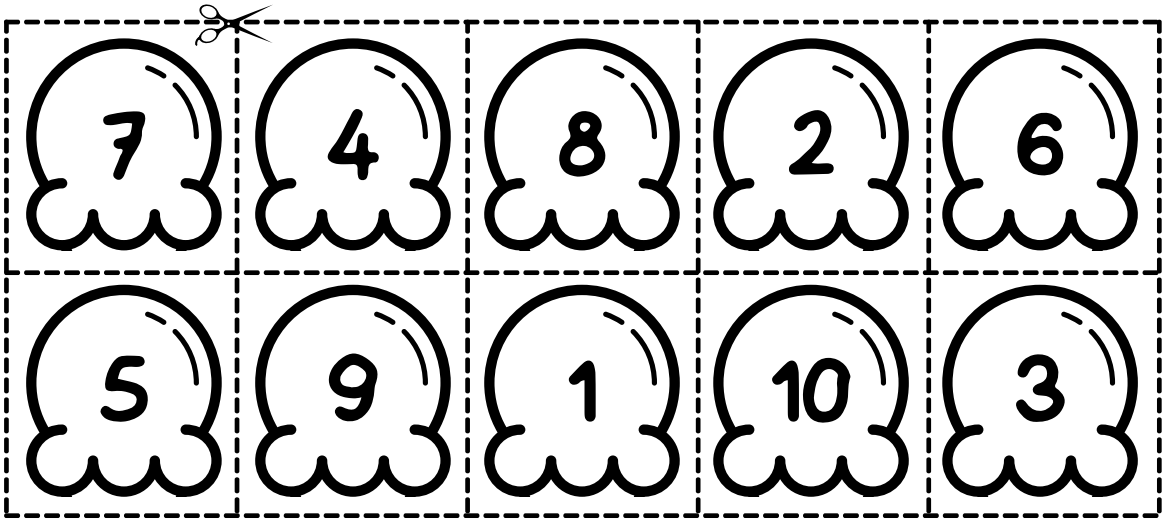

DONDURMALARDAKİ SAYILARIN ÜZERİNDEN GEÇELİM. DONDURMALARI ÇİZGİLERİNDEN KESEREK SIRASIYLA KÜLAHLARA YAPIŞTIRALIM.

@esra_ogretmenimm

SAYILARI SIRALAMA

Sayıları keserek sırasıyla tabloya yapıştıralım.

10	6	9	4	3
5	8	2	1	9

@esra_ogretmenimm

SAYILARI SIRALAMA

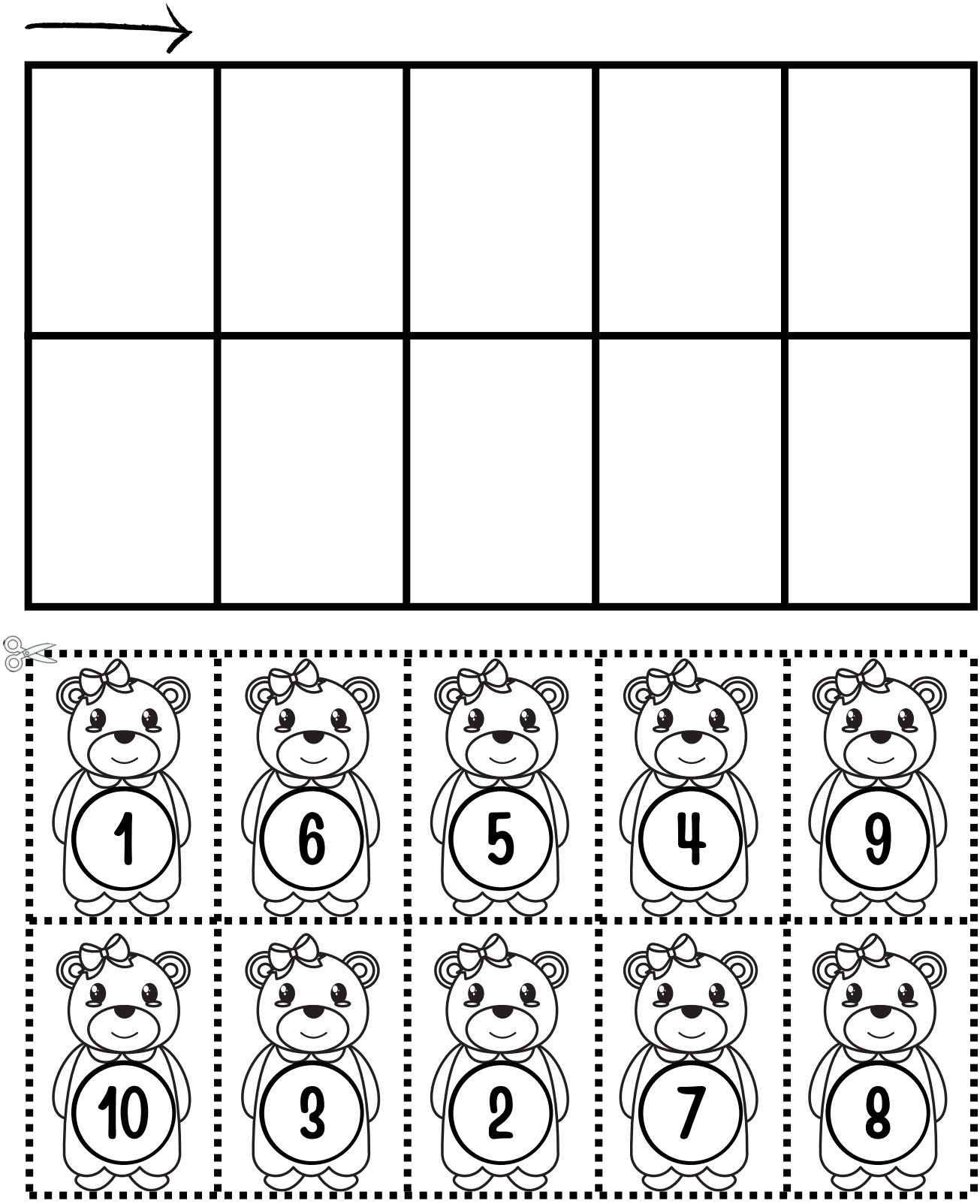

Sayıları keserek sırasıyla tabloya yapıştıralım.

@esra_ogretmenimm

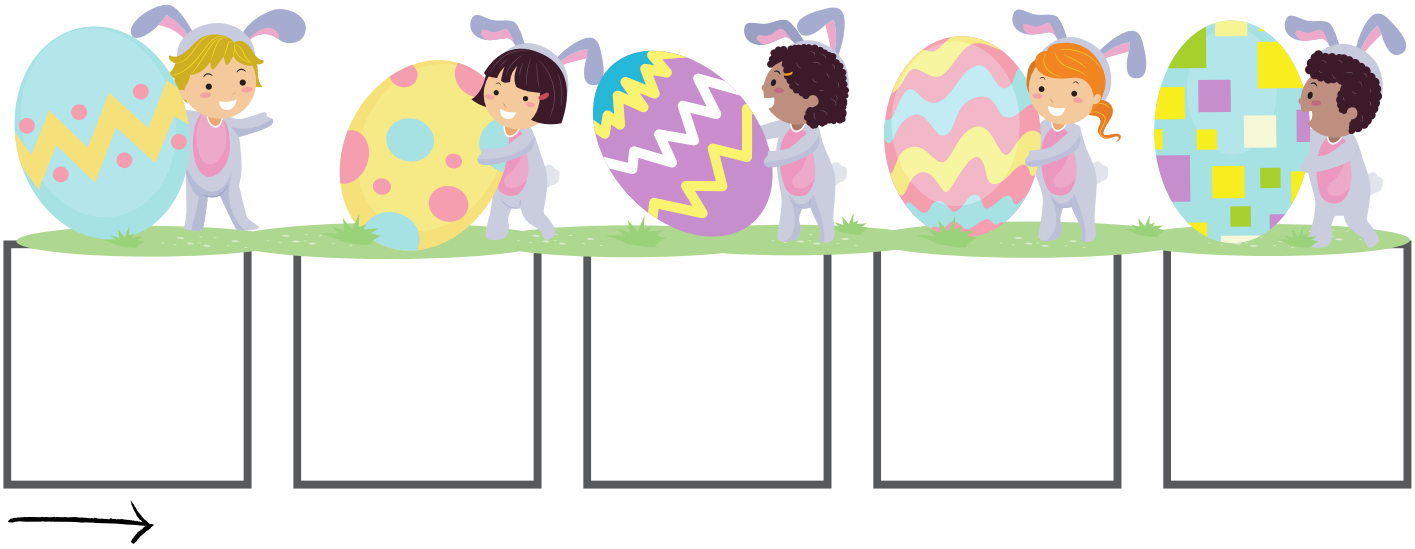

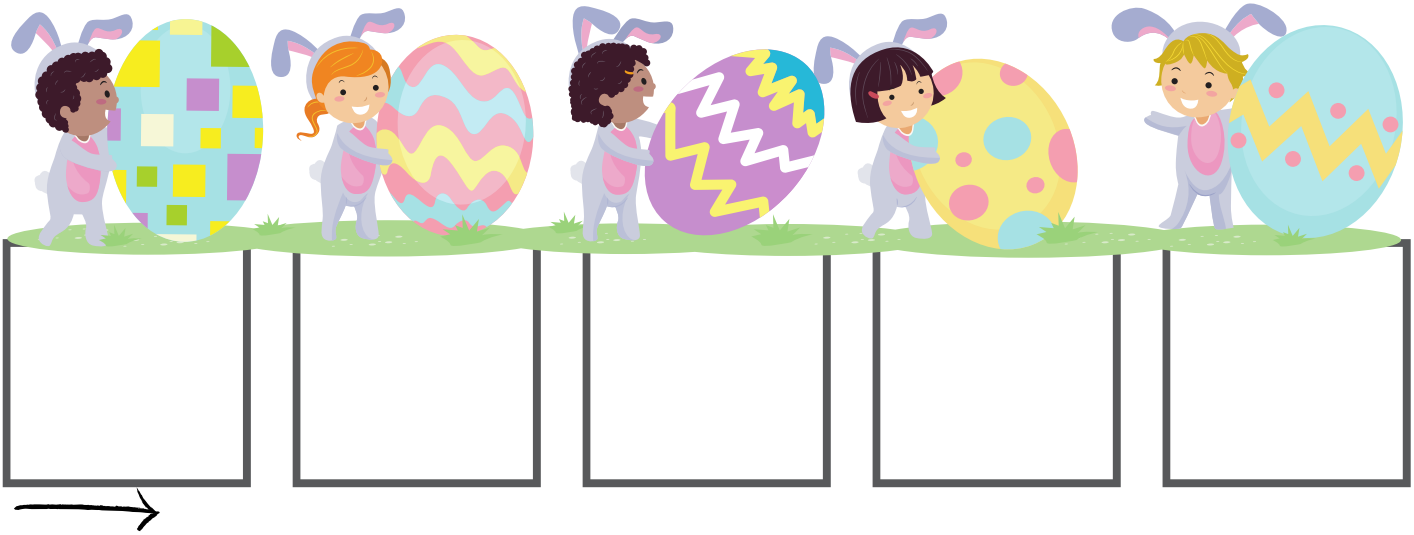

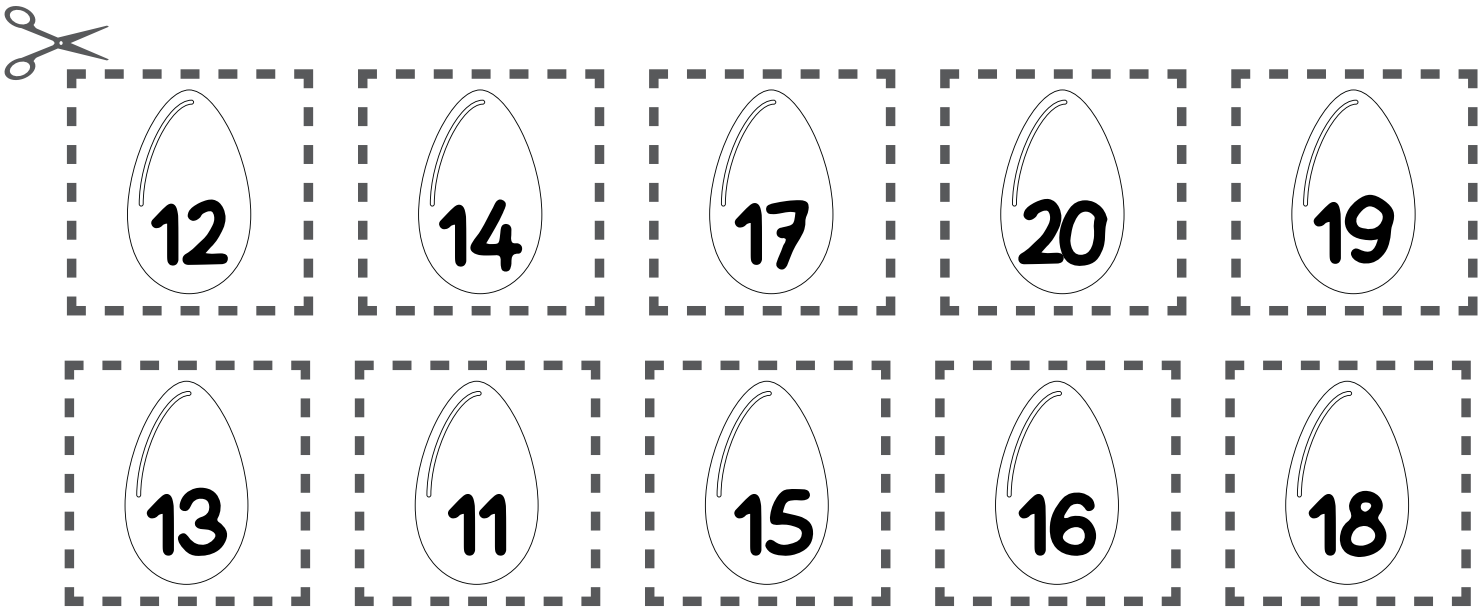

YUMURTALARDAKİ SAYILARIN ÜZERİNDEN GEÇELİM.
YUMURTALARI ÇİZGİLERİNDEN KESEREK SIRASIYLA KÜLAHLARA YAPIŞTIRALIM.

@esra_ogretmenimm

SAYILARI SIRALAMA

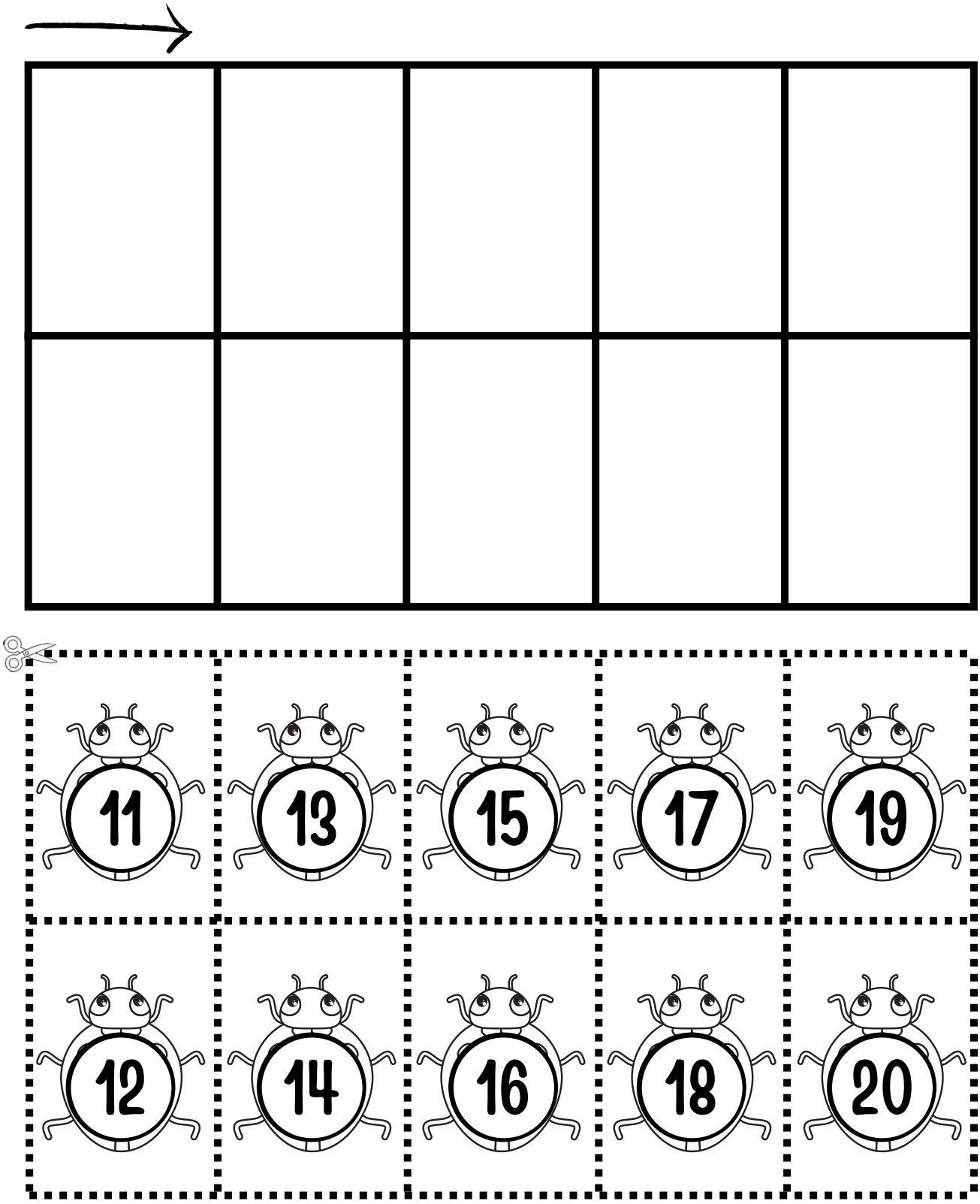

Sayıları keserek sırasıyla tabloya yapıştıralım.

@esra_ogretmenimm

SAYILARI SIRALAMA

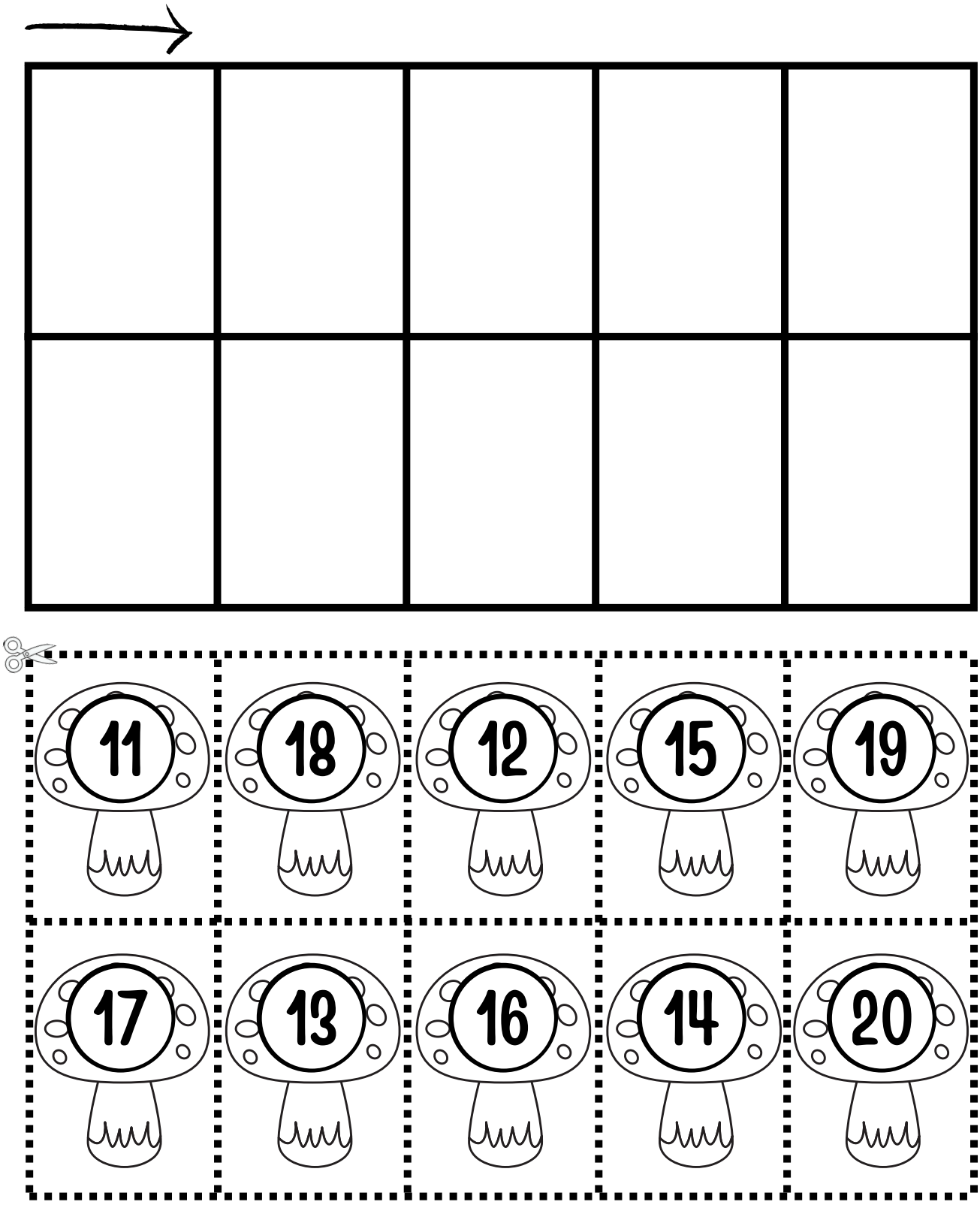

Sayıları keserek sırasıyla tabloya yapıştıralım.

@esra_ogretmenimm