Aşağıda verilen görsellerin kaç birim kare olduklarını bulalım.

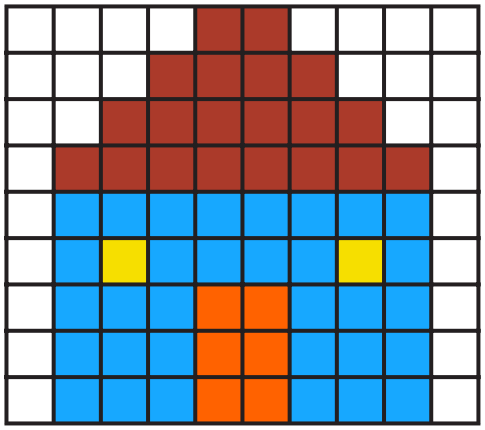

..... birim kare

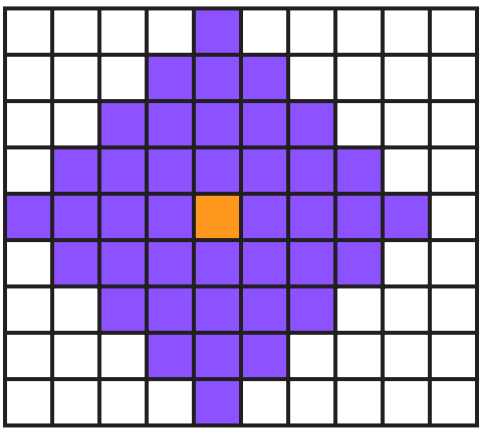

..... birim kare

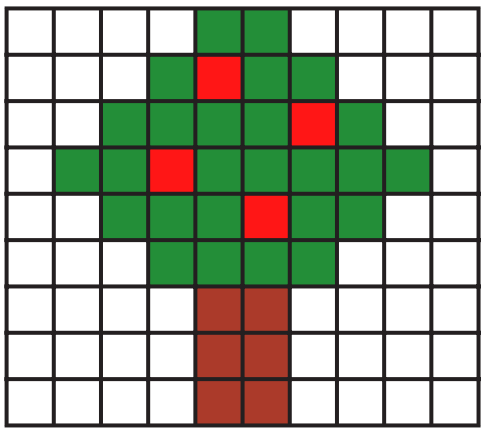

..... birim kare

Aşağıdaki alanlara belirtilen birim kare sayısına sahip şekiller çizelim.

10 birim kare

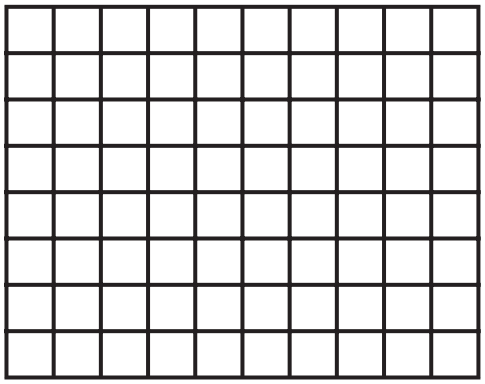

18 birim kare

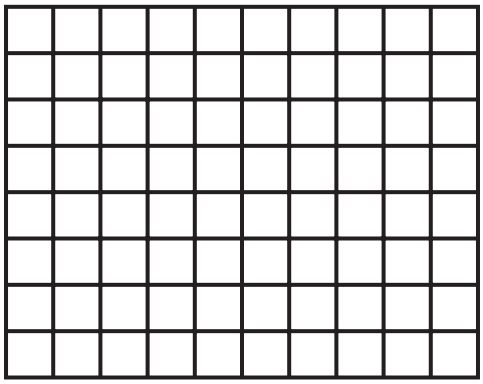

24 birim kare

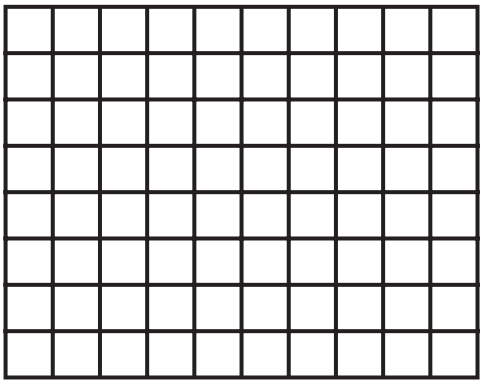

15 birim kare

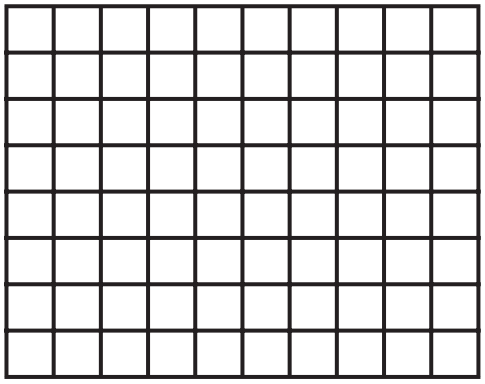

21 birim kare

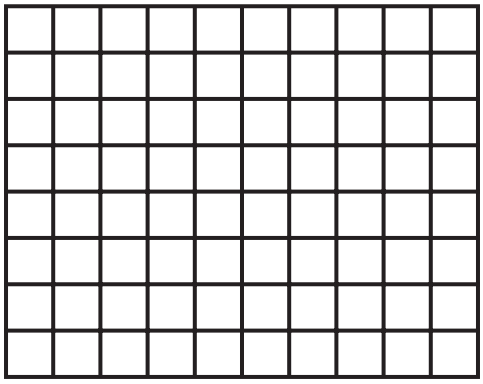

16 birim kare

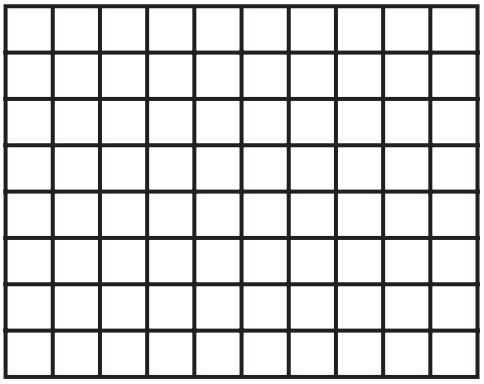

12 birim kare

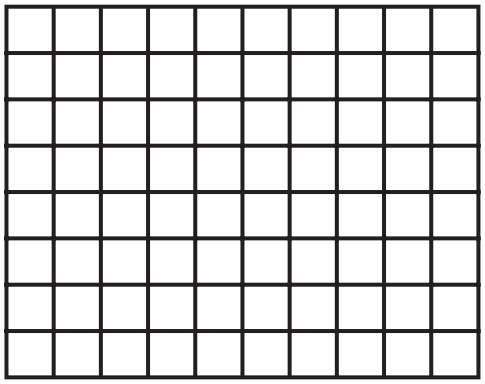

14 birim kare

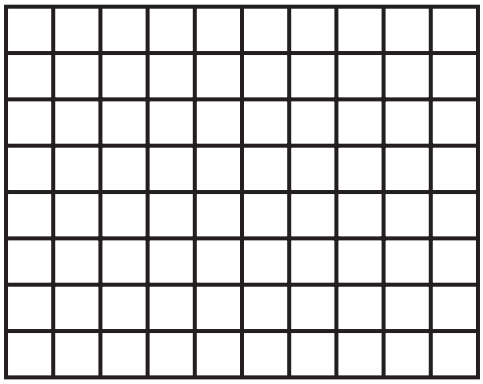

20 birim kare

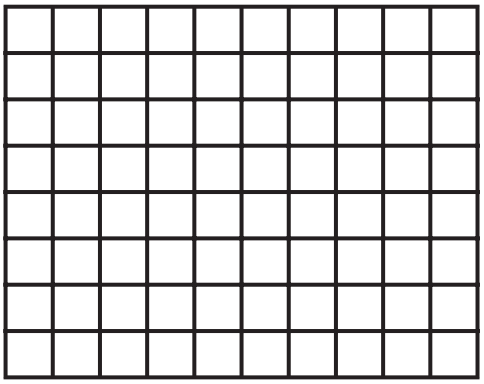