5'ER SAYMA

Eksik olan sayıları yazalım.

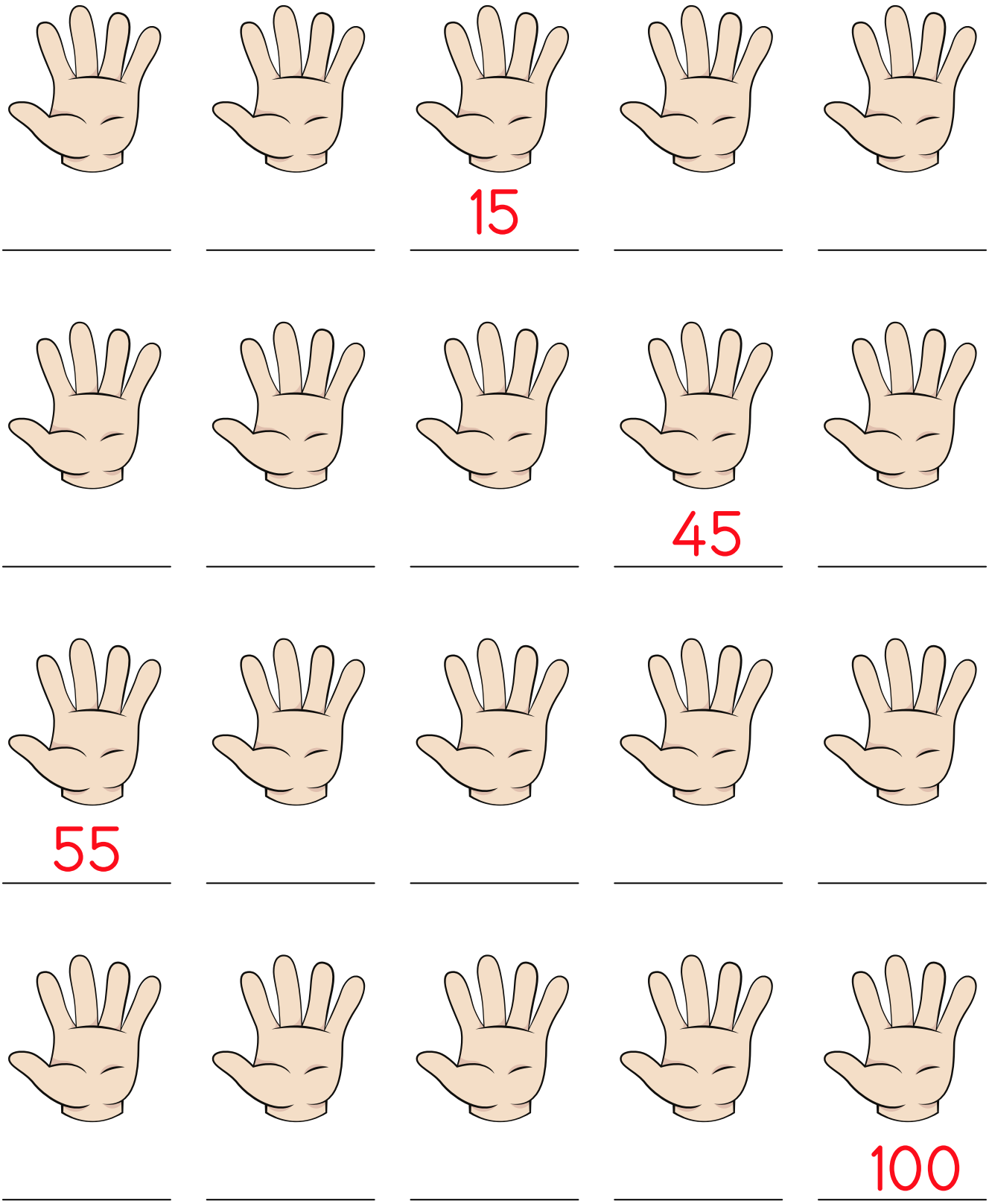

esra_ogretmenimm

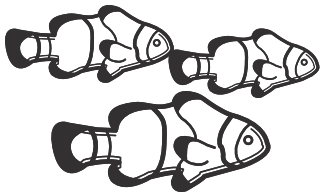

5'er Sayma

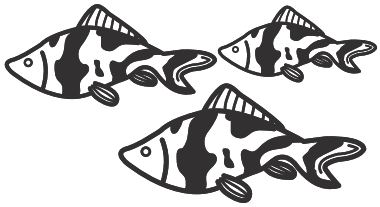

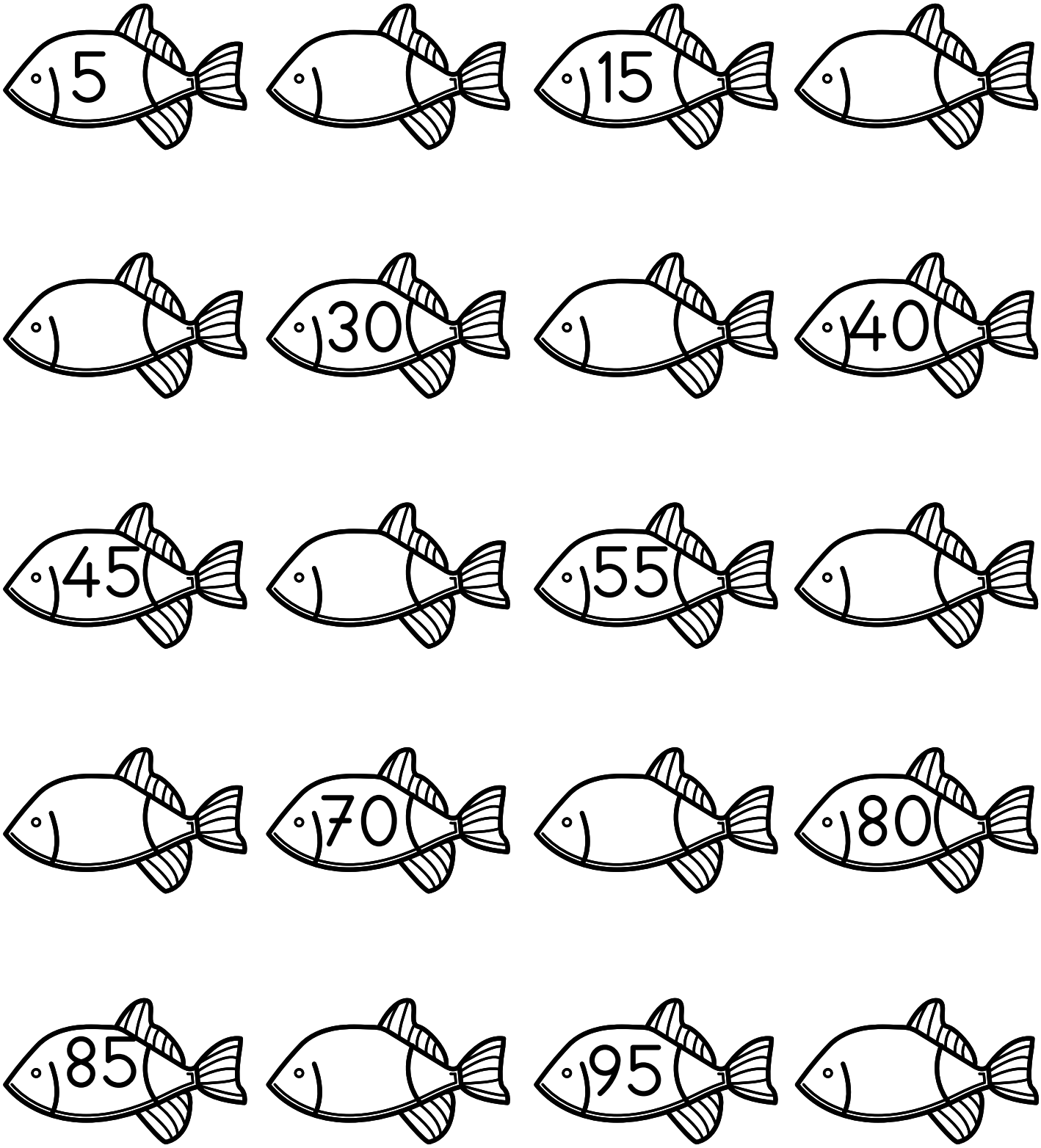

esra_ogretmenimm

ŞAPKALARIN ÜZERİNDE EKSİK OLAN SAYILARI YAZALIM.

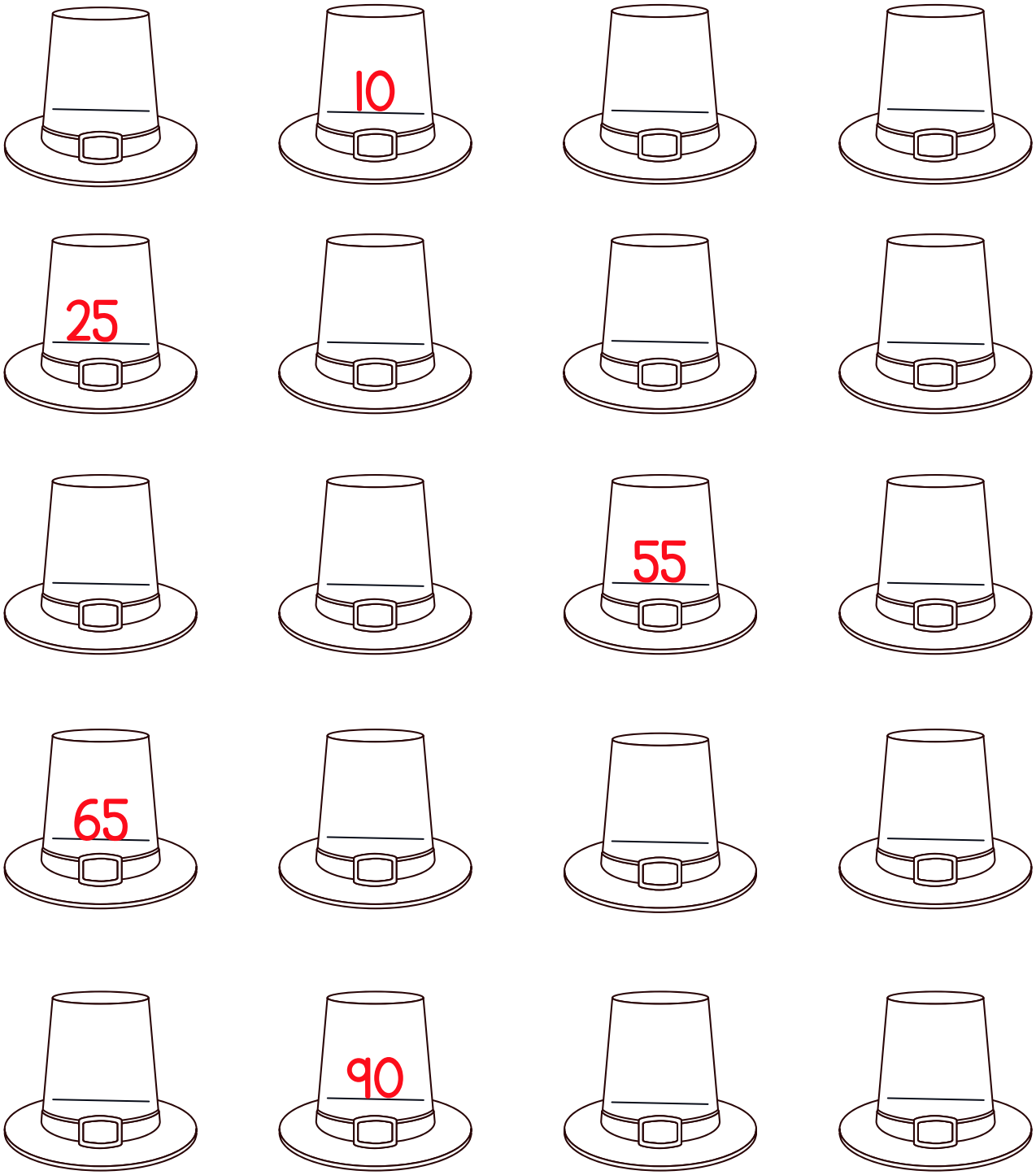

Aşağıdaki boşluğa beşer beşer sayarak yazalım.

@esra_ogretmenimm