KESİRLERİN OKUNUŞU

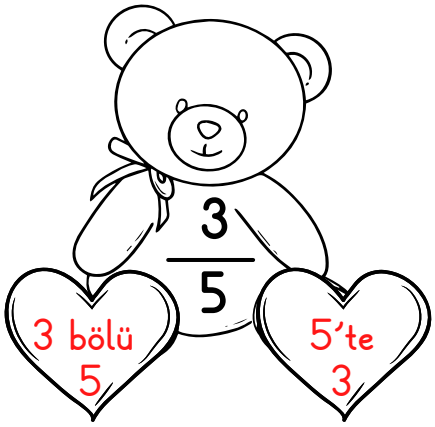

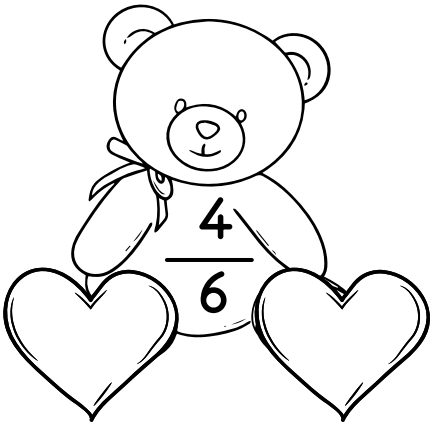

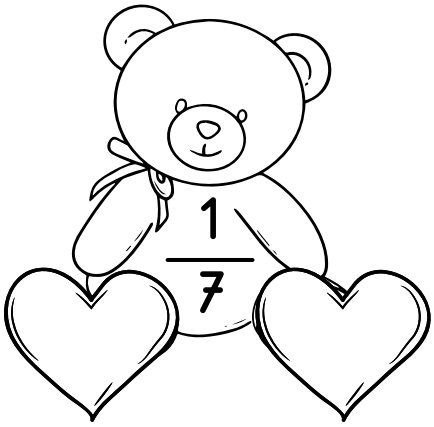

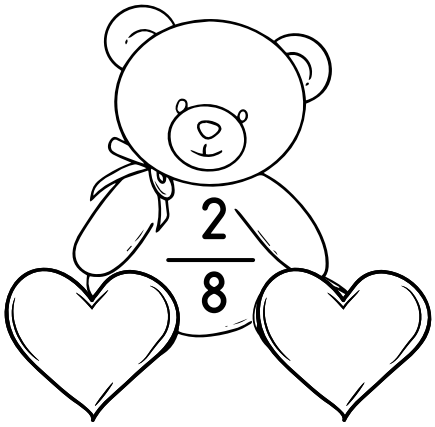

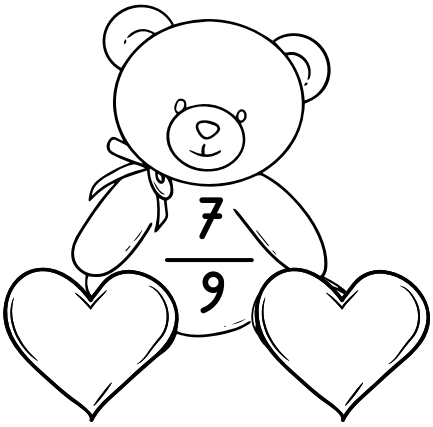

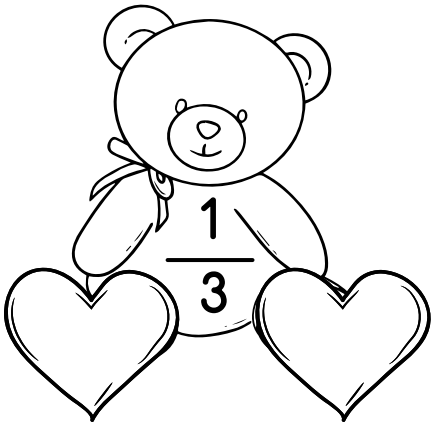

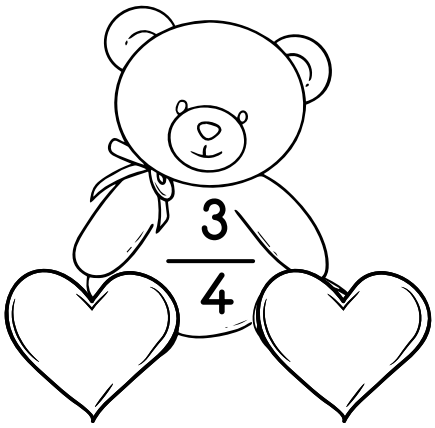

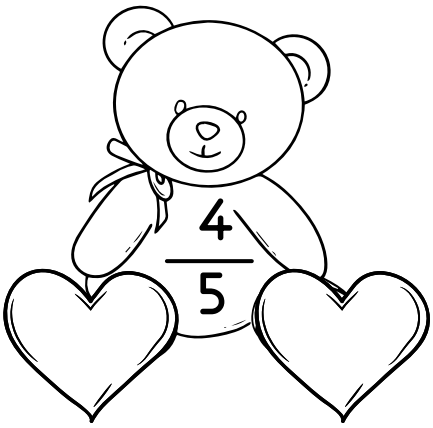

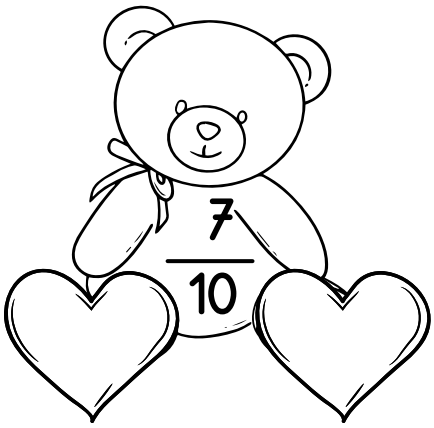

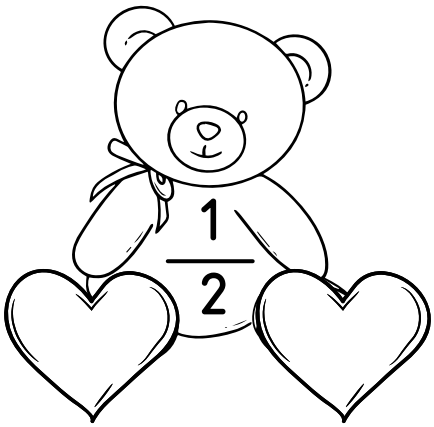

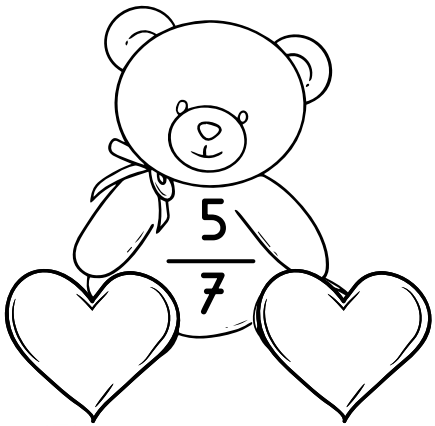

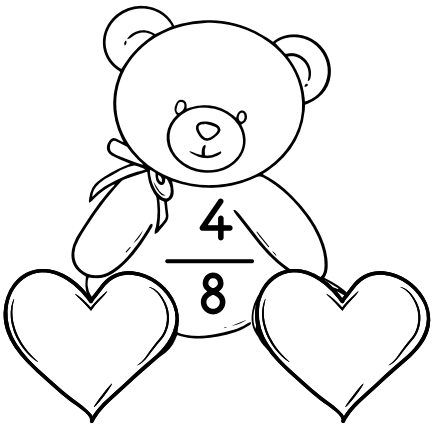

Ayıkların üzerinde verilen kesirlerin okunuşlarını örnekteki gibi yazalım.

esra_ogretmenimm

PİZZA DİLİMLERİ

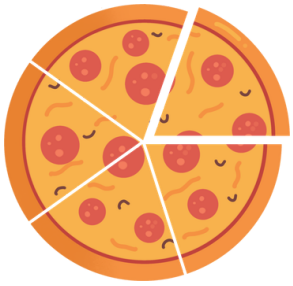

Pizza dilimlerinde gösterilen kesirleri örnekteki gibi yazalım. Kesirlerin okunuşunu keserek pizza dilimlerinin altına yapıştıralım.

$\frac{1}{5}$

beşte bir

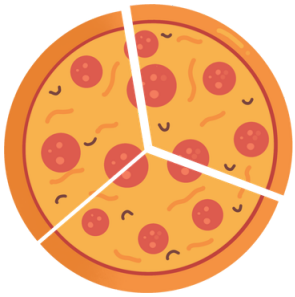

$\frac{\quad}{\quad}$

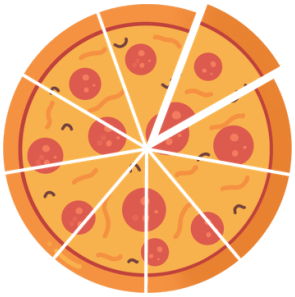

$\frac{\quad}{\quad}$

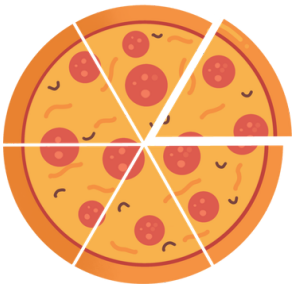

$\frac{\quad}{\quad}$

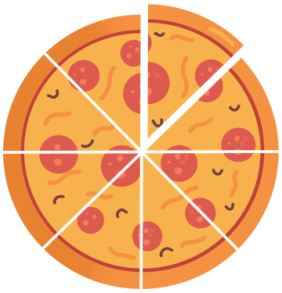

$\frac{\quad}{\quad}$

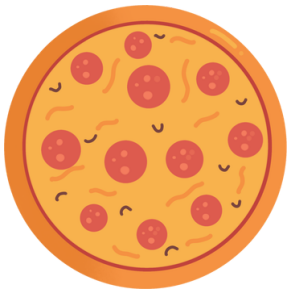

$\frac{\quad}{\quad}$

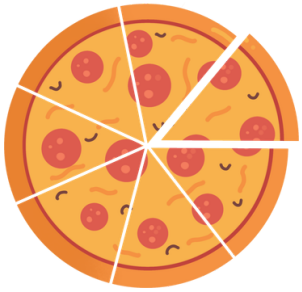

$\frac{\quad}{\quad}$

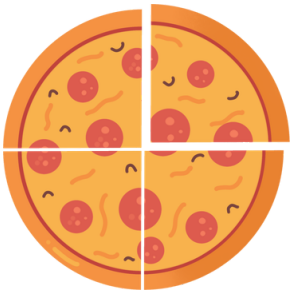

$\frac{\quad}{\quad}$

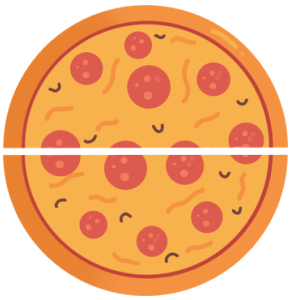

$\frac{\quad}{\quad}$

beşte bir	bütün	altıda bir
dörtte bir	dokuzda bir	ikide bir
yedide bir	üçte bir	sekizde bir

esra_ogretmenimm

KESİRLER

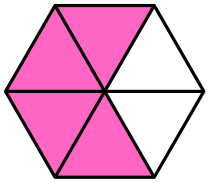

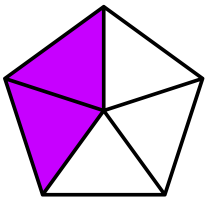

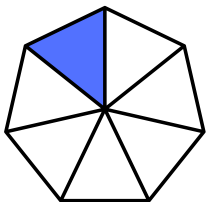

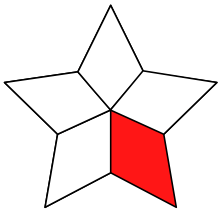

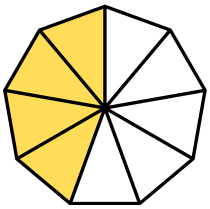

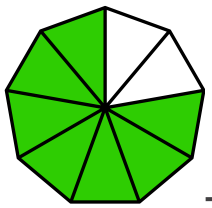

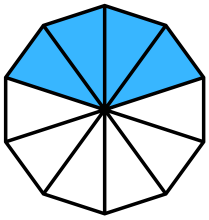

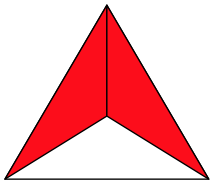

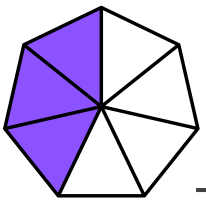

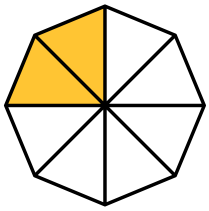

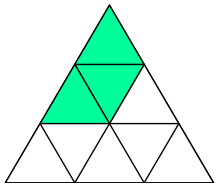

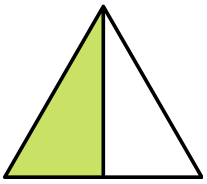

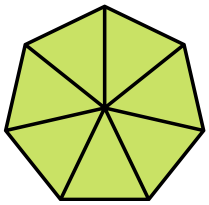

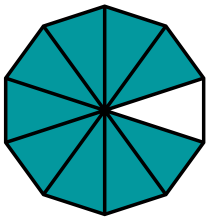

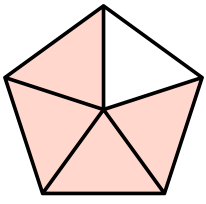

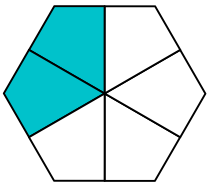

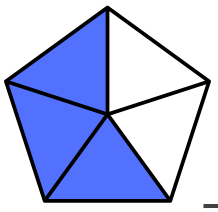

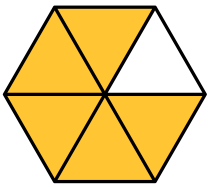

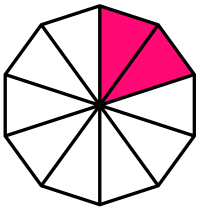

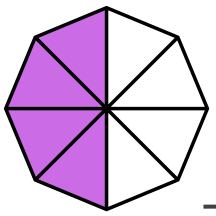

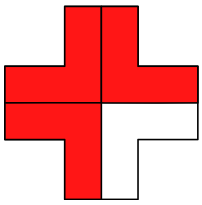

• Şekillerde gösterilen kesirleri yazalım.

$\frac{4}{6}$

Altıda dört