Saatleri Okuyalım

• Saatlerin okunuşlarını ve yazılışlarını yazalım.

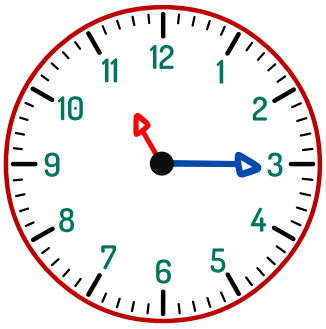

11.15

On biri çeyrek geçiyor

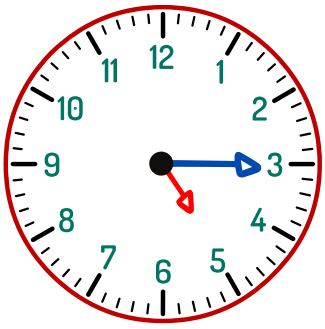

.

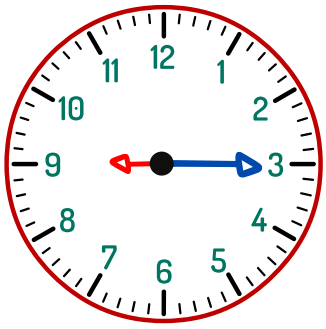

.

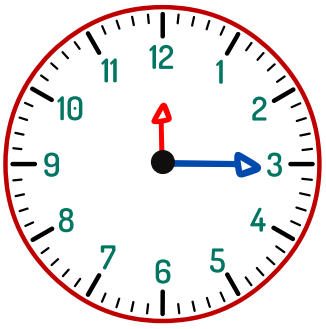

.

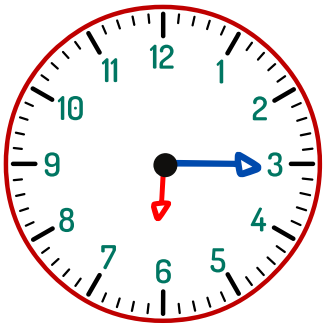

.

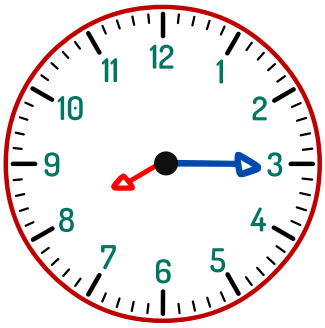

.

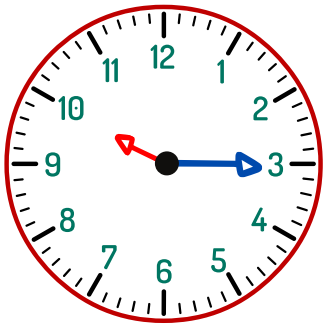

.

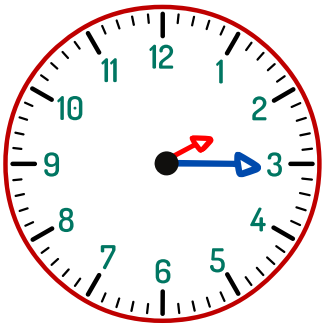

.

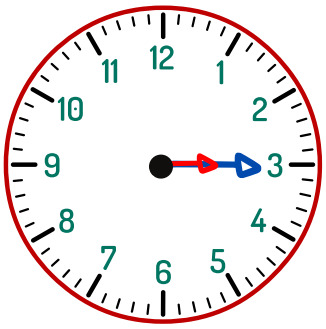

.

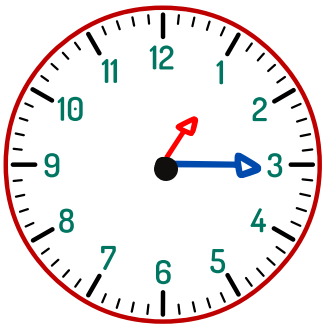

.

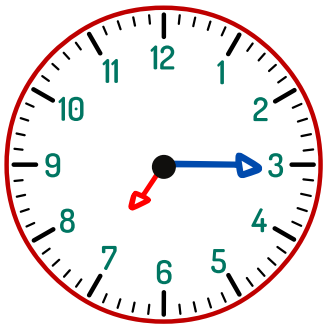

.

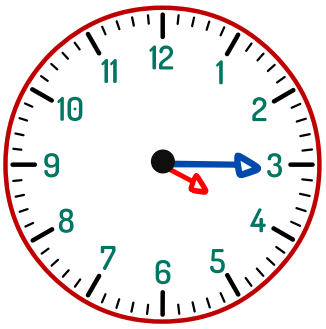

.

ZAMANLARI BULALIM

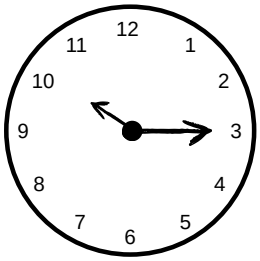

Saat üzerinde gösterilen zamanları ve okunuşlarını örnekteki gibi yazalım.

YAZILIŞI: 10.15

OKUNUŞU: Onu çeyrek geçiyor

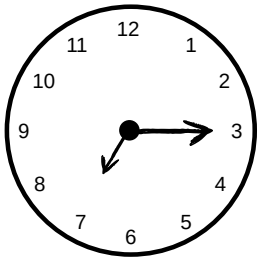

YAZILIŞI: _____

OKUNUŞU: _____

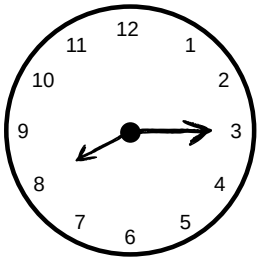

YAZILIŞI: _____

OKUNUŞU: _____

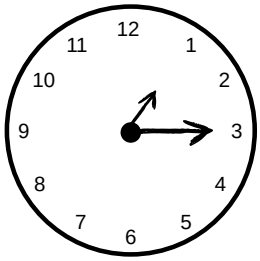

YAZILIŞI: _____

OKUNUŞU: _____

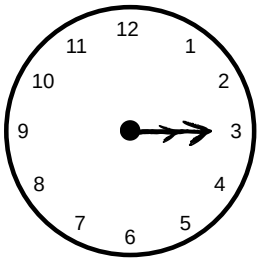

YAZILIŞI: _____

OKUNUŞU: _____

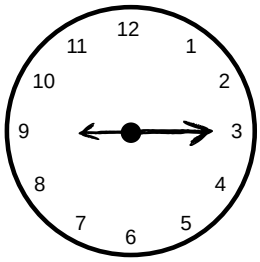

YAZILIŞI: _____

OKUNUŞU: _____

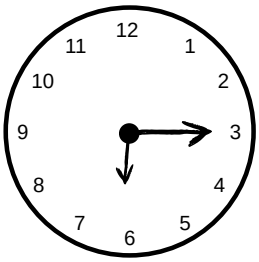

YAZILIŞI: _____

OKUNUŞU: _____

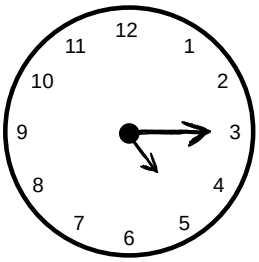

YAZILIŞI: _____

OKUNUŞU: _____

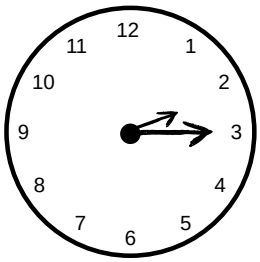

YAZILIŞI: _____

OKUNUŞU: _____

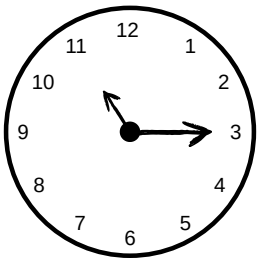

YAZILIŞI: _____

OKUNUŞU: _____

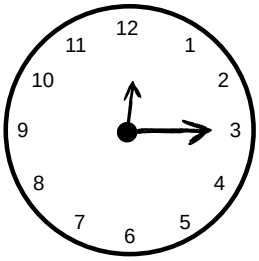

YAZILIŞI: _____

OKUNUŞU: _____

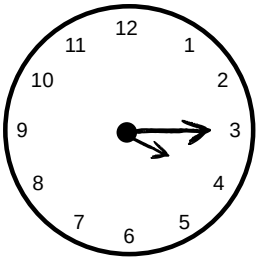

YAZILIŞI: _____

OKUNUŞU: _____

www.eglenerekogrenelim.com

ÇEYREK SAATLERİ ÖĞRENİYORUM

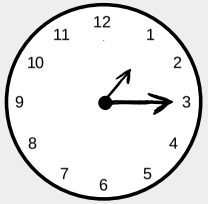

Analog | Dijital | Okunuşu

01.15

Biri çeyrek geçiyor.

Analog | Dijital | Okunuşu

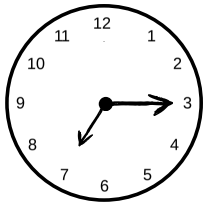

Analog | Dijital | Okunuşu

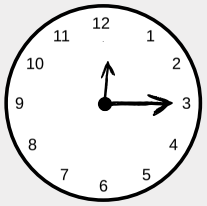

Analog | Dijital | Okunuşu

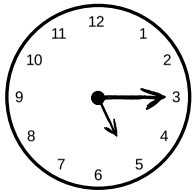

Analog | Dijital | Okunuşu

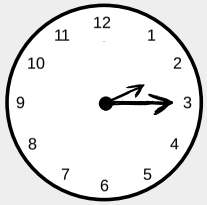

Analog | Dijital | Okunuşu

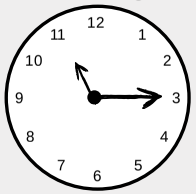

Analog | Dijital | Okunuşu

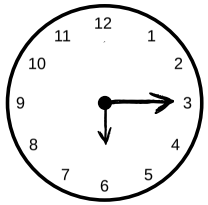

Analog | Dijital | Okunuşu

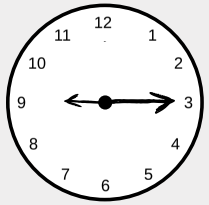

Analog | Dijital | Okunuşu

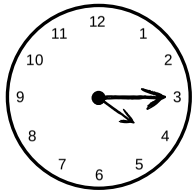

Analog | Dijital | Okunuşu

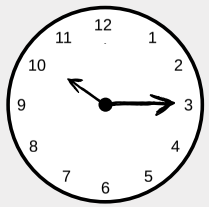

www.eglenerekogrenelim.com