1.GÜN

MATEMATİK

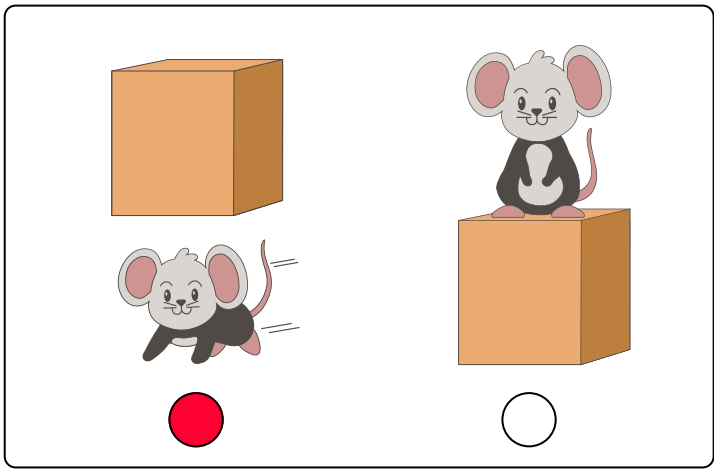

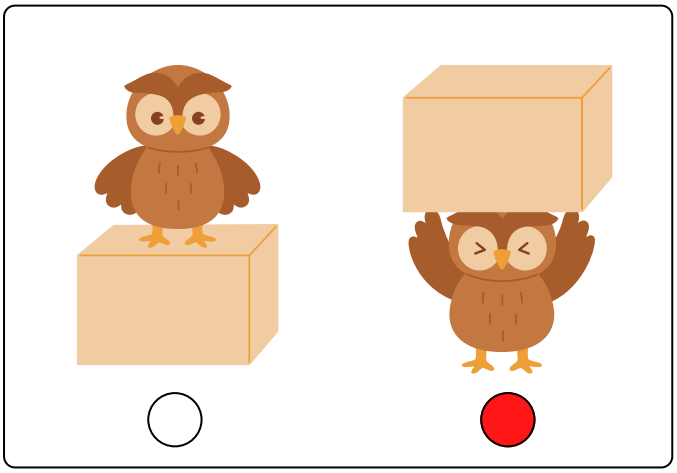

Kutunun altında yer alan hayvanların kutucuğunu maviye, üstünde yer alan hayvanların kutucuğunu pembeye boyayalım.

Kutunun içinde yer alan hayvanların kutucuğunu sarıya, dışında yer alan hayvanların kutucuğunu mora boyayalım.

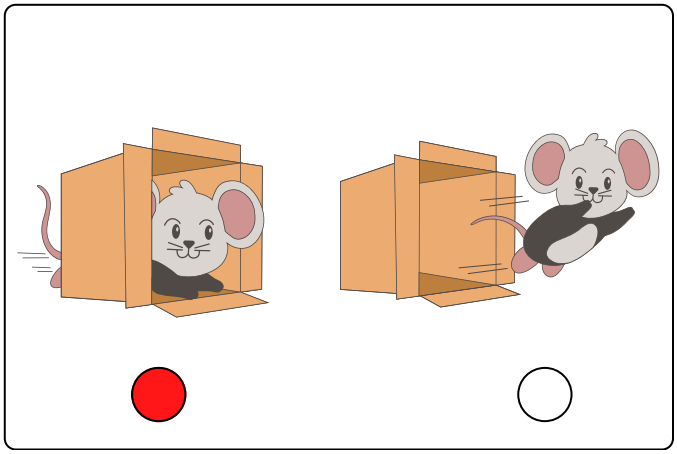

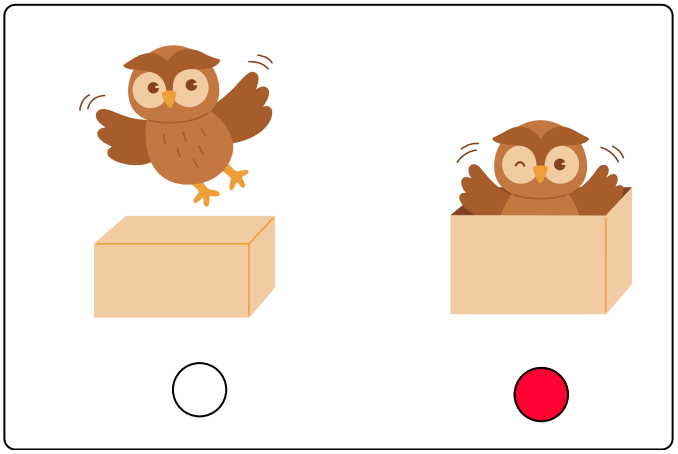

Kutuya daha yakın olan hayvanların kutucuğunu boyayalım.

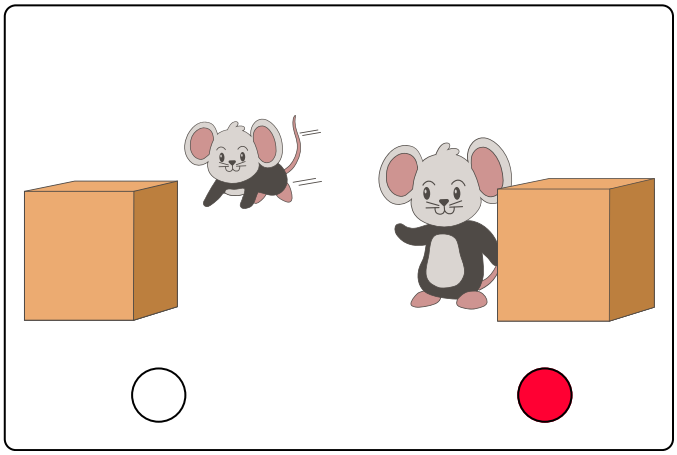

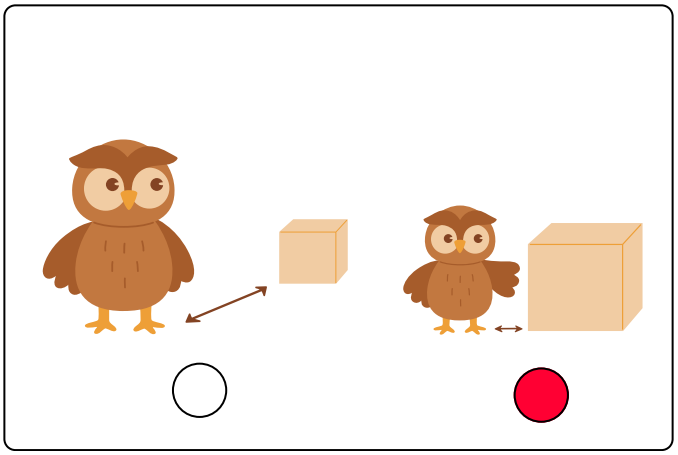

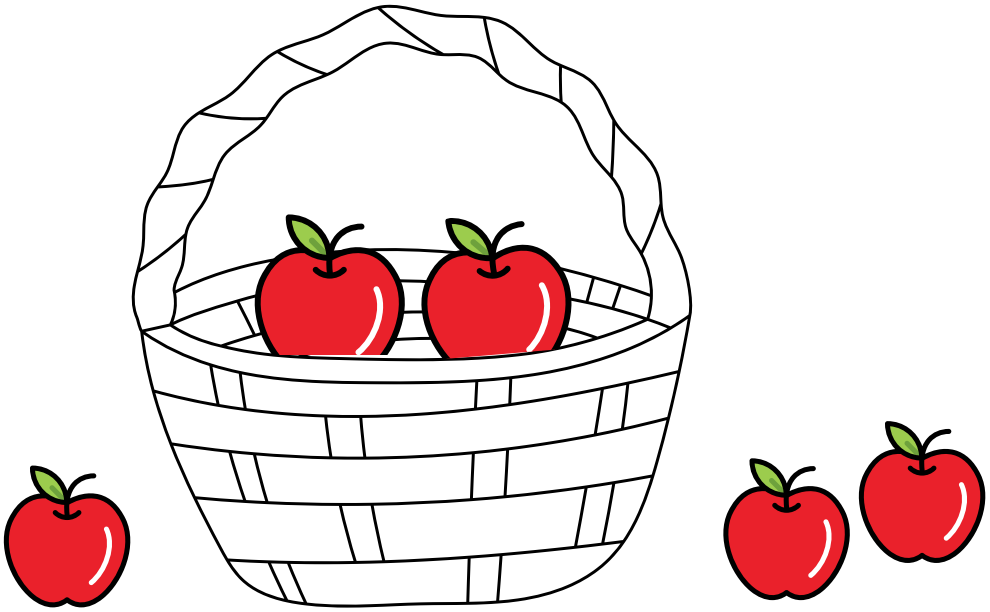

▶Aşağıdaki sepeti istediğimiz renklerle boyayalım. Sepetin içine 2 elma, dışına 3 elma çizelim.

▶Anne ördeğe en yakın olan civcivi sarıya, en uzak olan civcivi istediğimiz bir renge boyayalım.

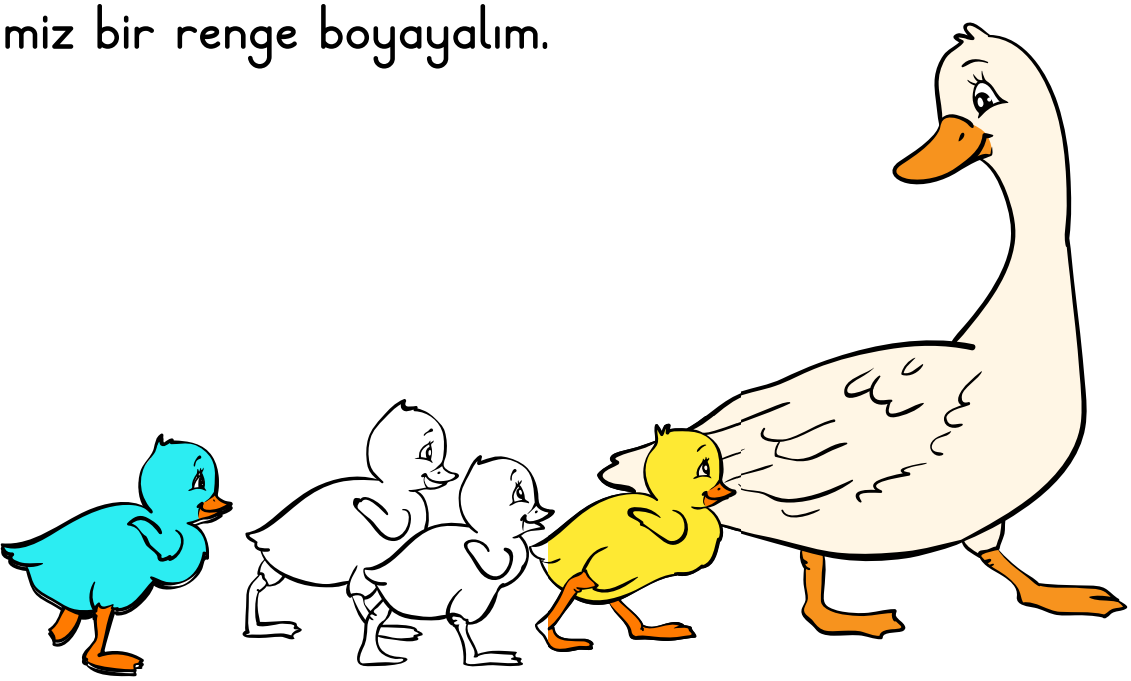

▶En yüksekteki bulutu koyu maviye, en alçaktaki bulutu açık maviye boyayalım.

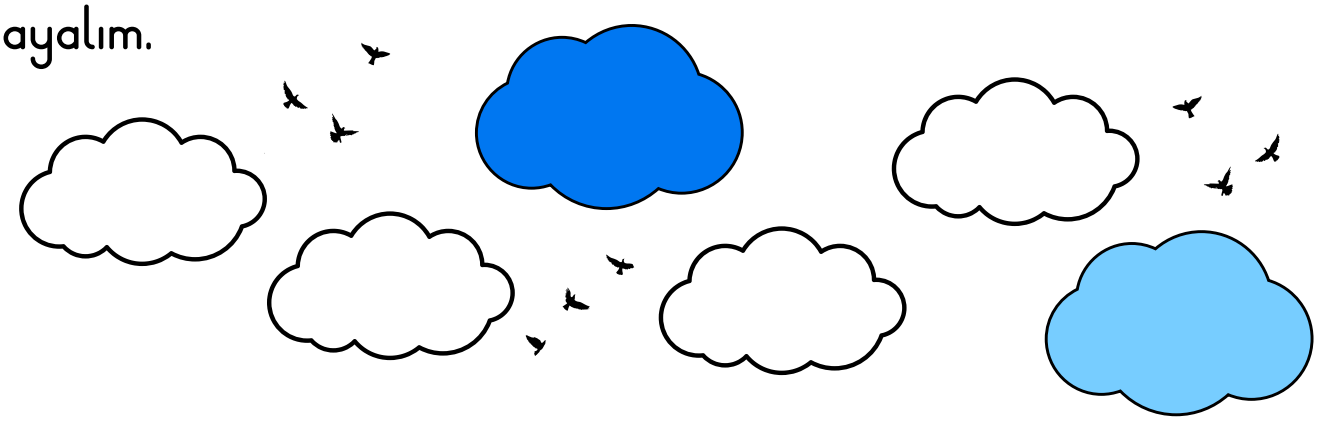

2.GÜN

MATEMATİK

Kutunun önünde yer alan hayvanların kutucuğunu işaretleyelim.

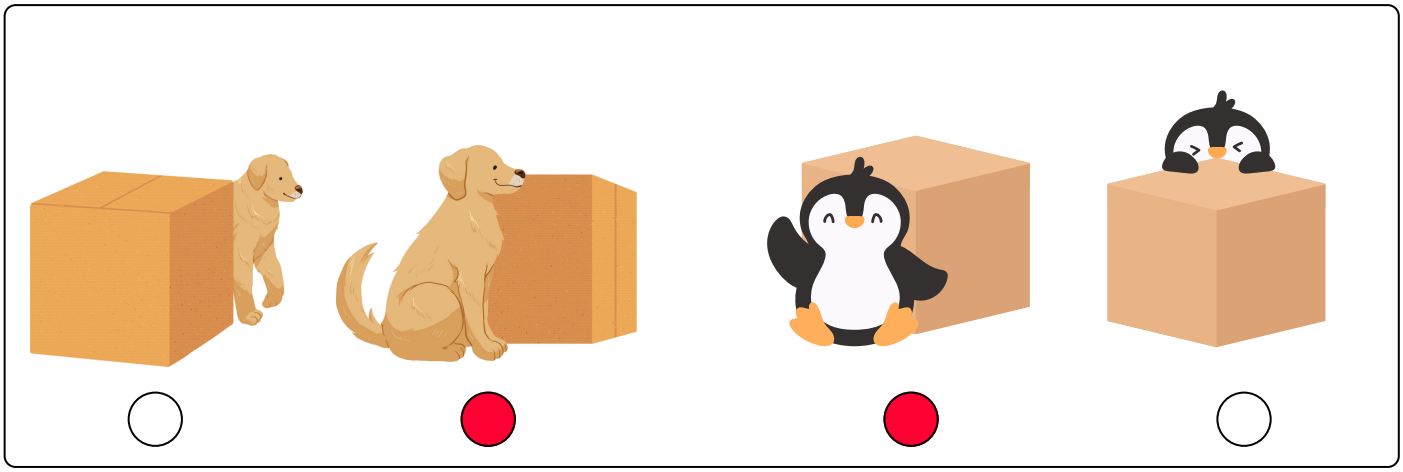

Hayvanların önüne yiyebileceği bir yiyecek çizelim.

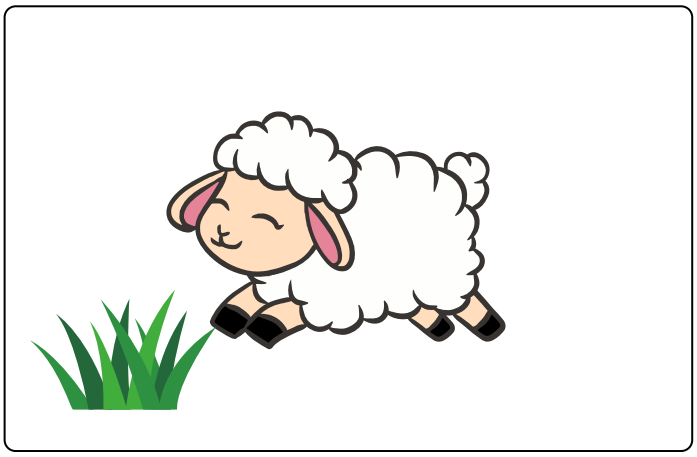

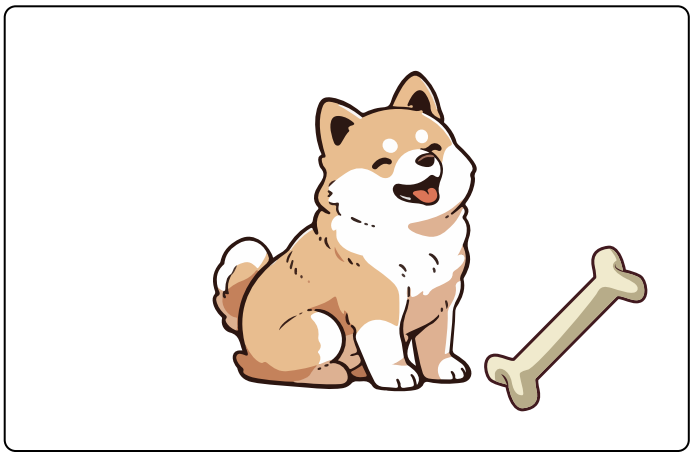

Arada olan kediyi bularak boyayalım.

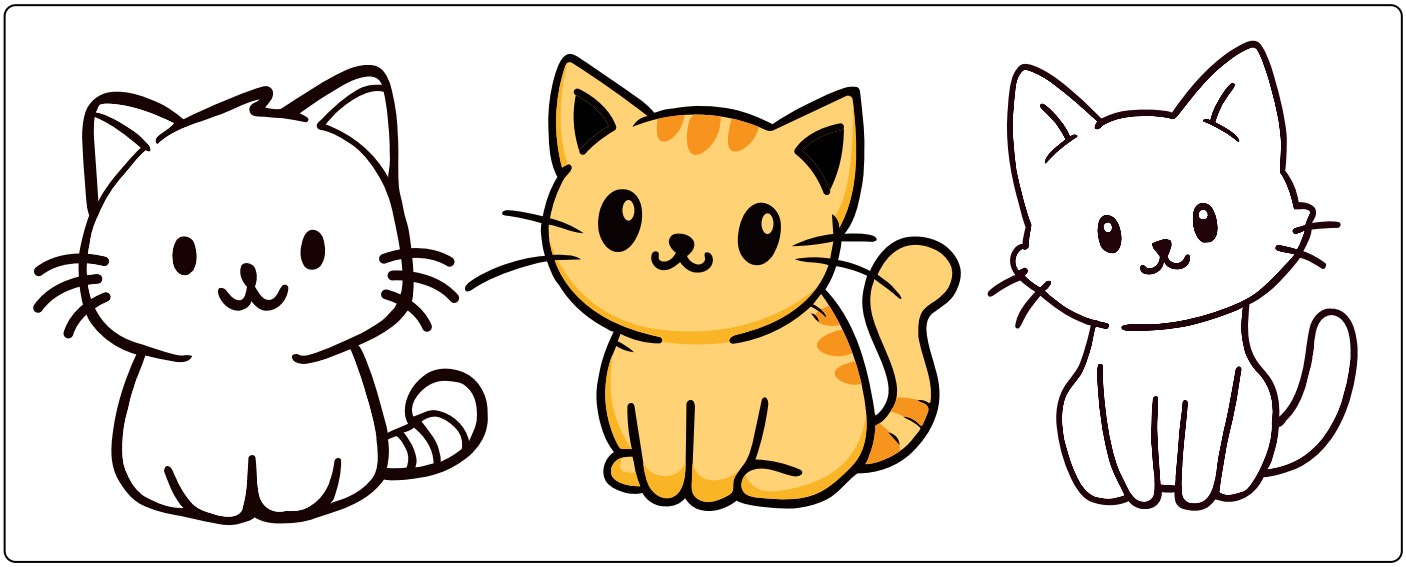

Aşağıdaki hayvanlardan büyük olanları işaretlleyelim.

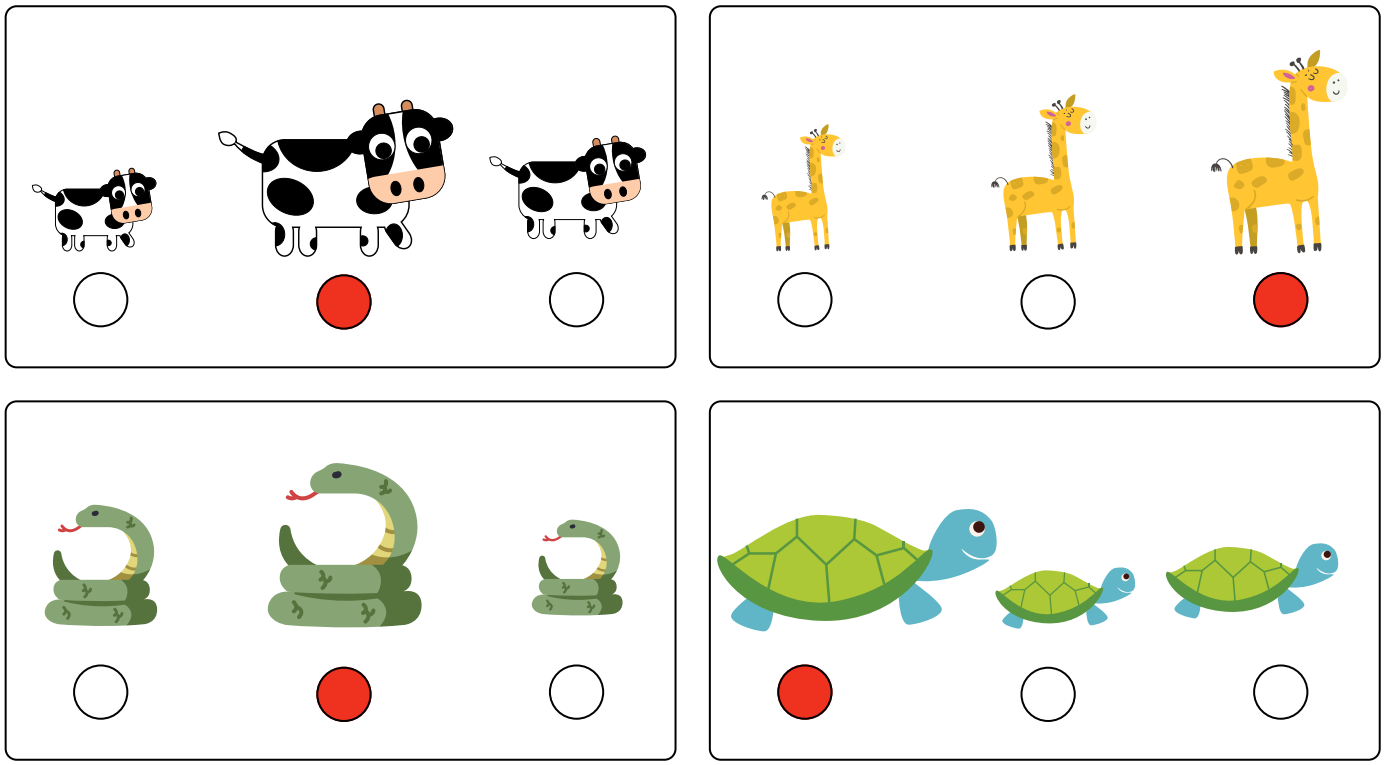

Aşağıdaki meyvelerden küçük olanları işaretleyelim.

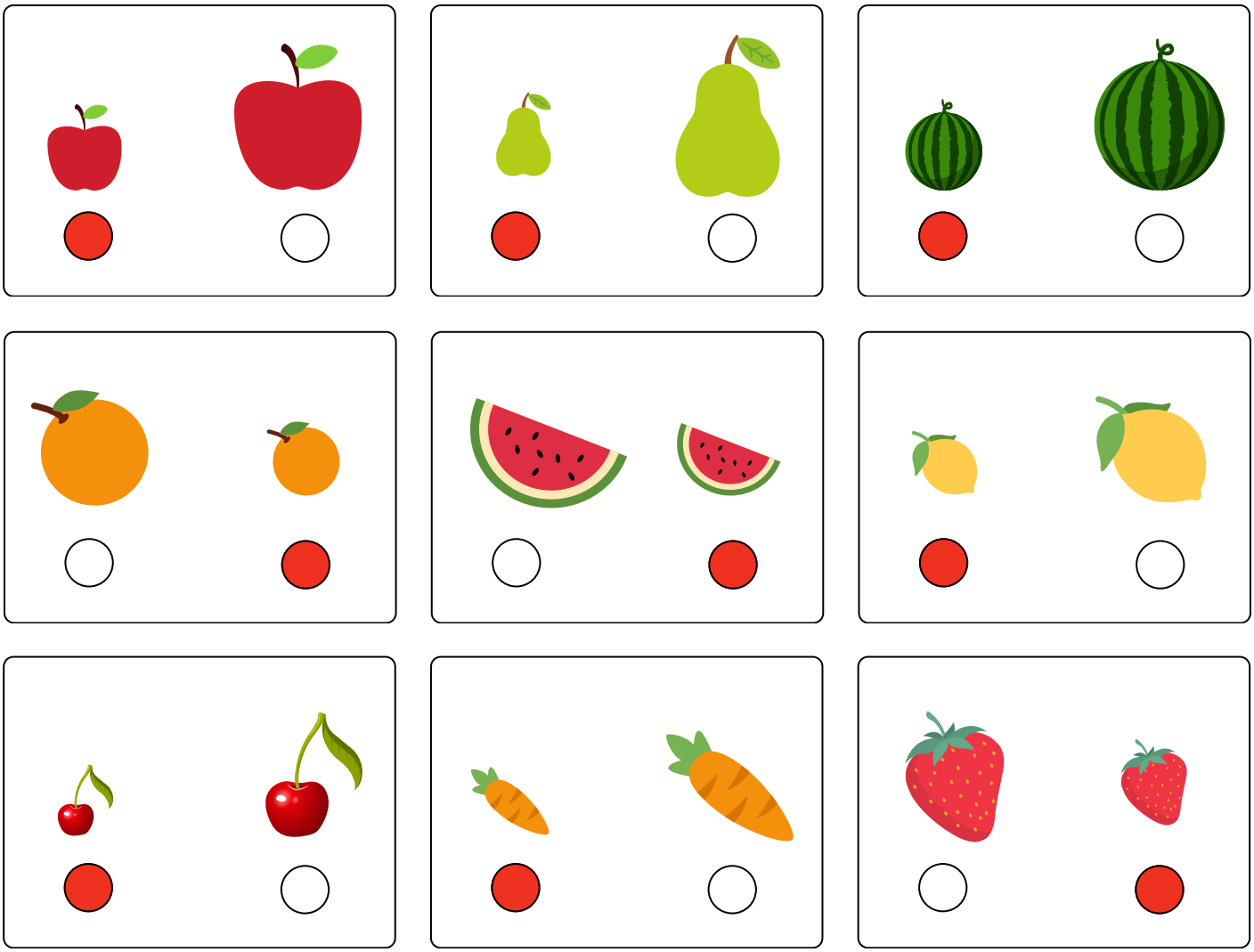

3.GÜN

MATEMATİK

▶Aşağıda verilen sayıları yazarak satırı tamamlayalım.

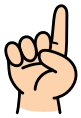

1 1 1 1 1

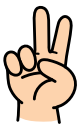

2 2 2 2 2

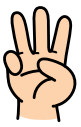

3 3 3 3 3

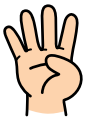

4 4 4 4 4

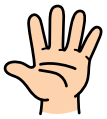

5 5 5 5 5

▶Varlıkları sayalım ve belirtilen sayı kadar varlığı boyayalım.

2 ▶ 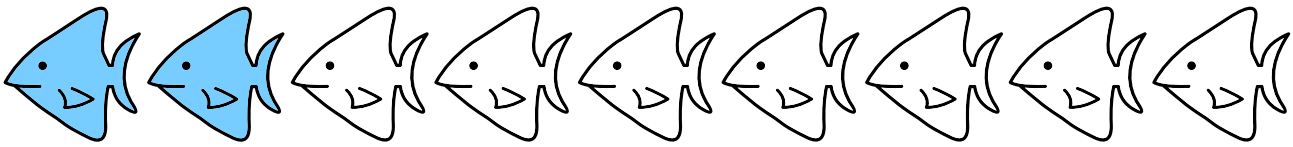

4 ▶ 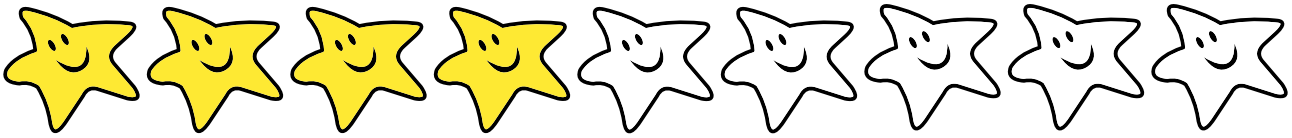

5 ▶ 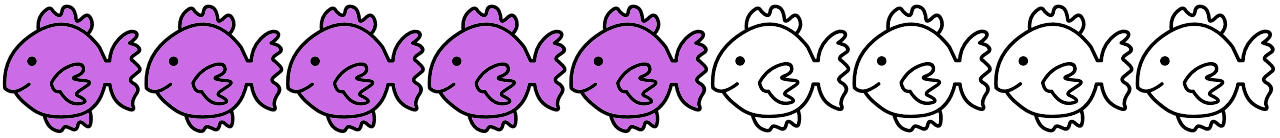

1 ▶ 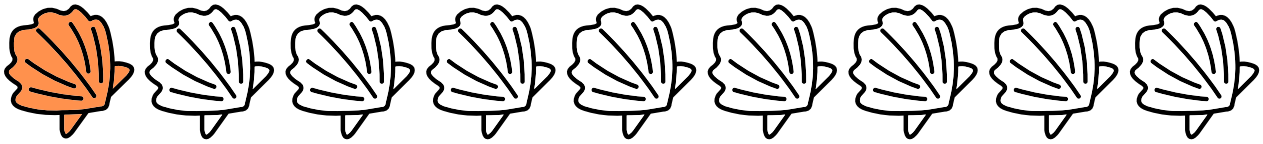

3 ▶ 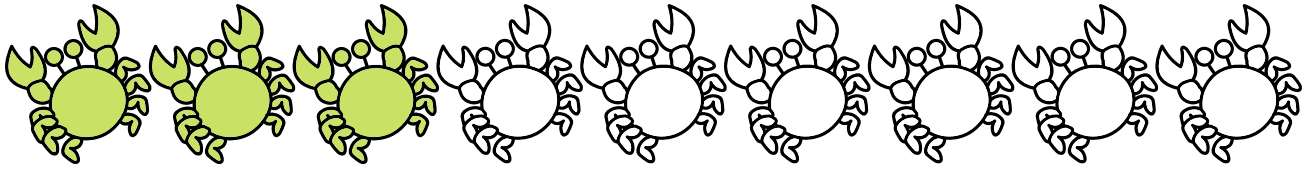

Varlıkları sayalım. Kaç tane olduklarını altlarına yazalım.

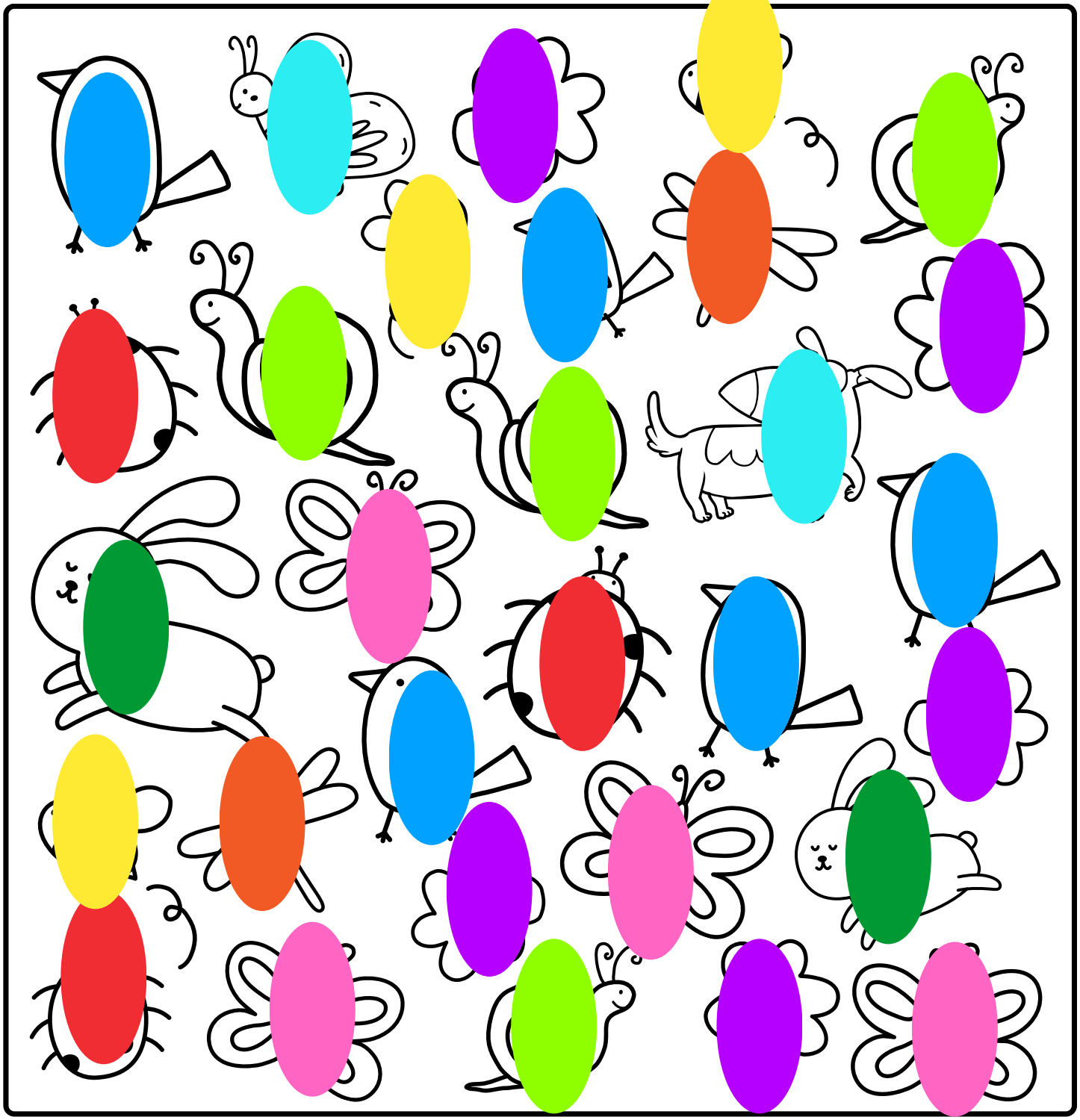

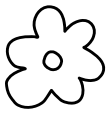

5

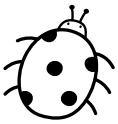

3

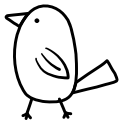

5

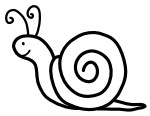

4

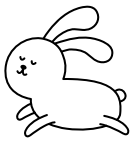

2

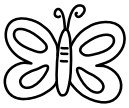

4

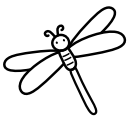

2

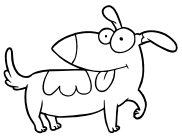

1

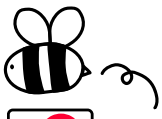

3

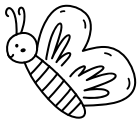

1

4.GÜN

MATEMATİK

▶Aşağıda verilen sayıları yazarak satırı tamamlayalım.

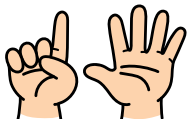

6 6 6 6

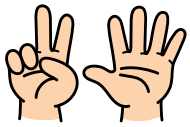

7 7 7 7

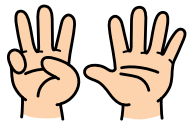

8 8 8 8

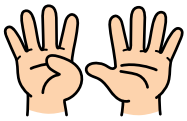

9 9 9 9

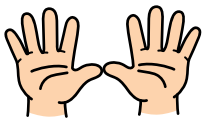

10 10 10 10

▶Varlıkları sayalım ve belirtilen sayı kadar varlığı boyayalım.

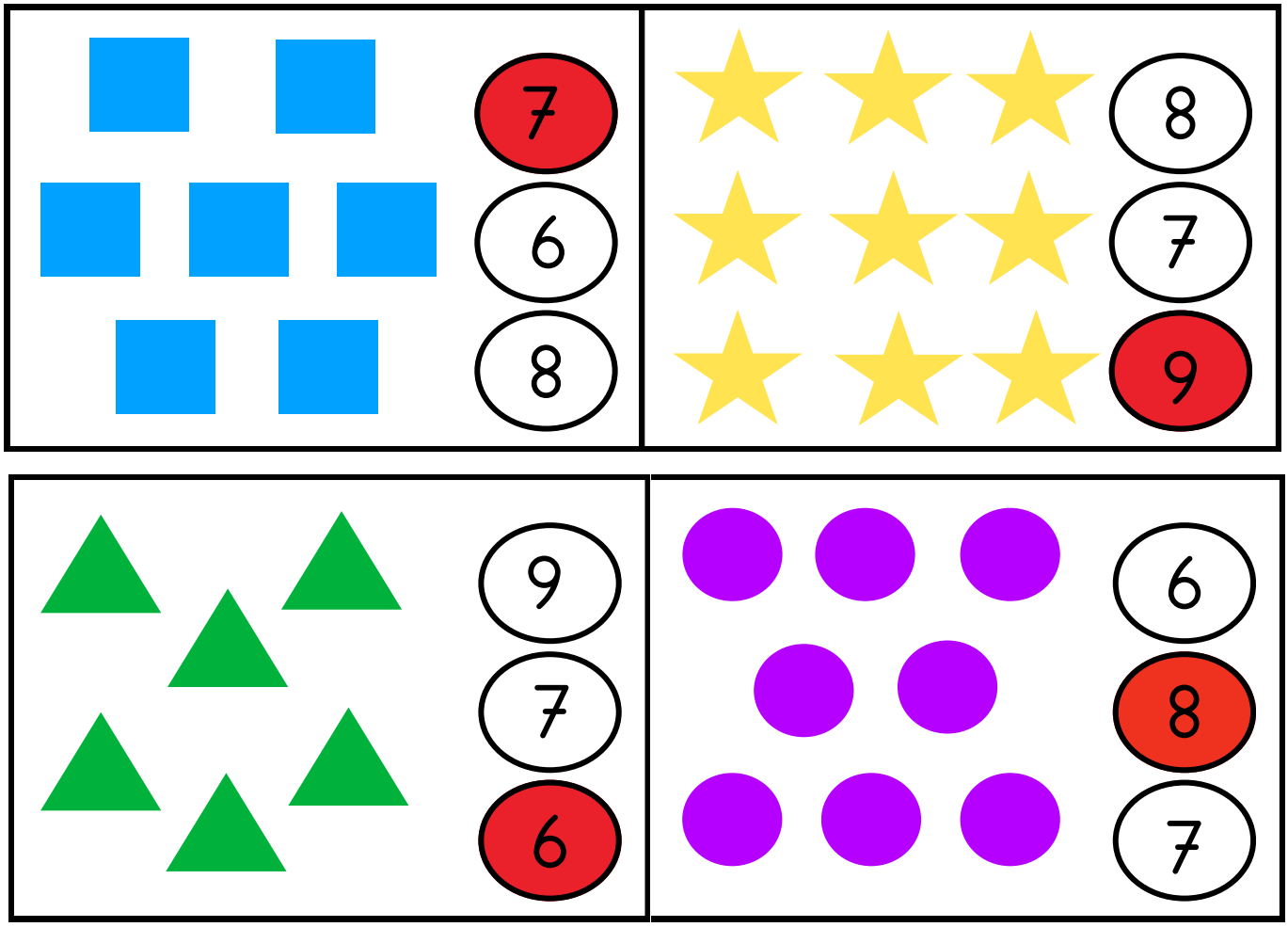

Varlıkları sayalım. Kaç tane olduklarını yanlarına yazalım.

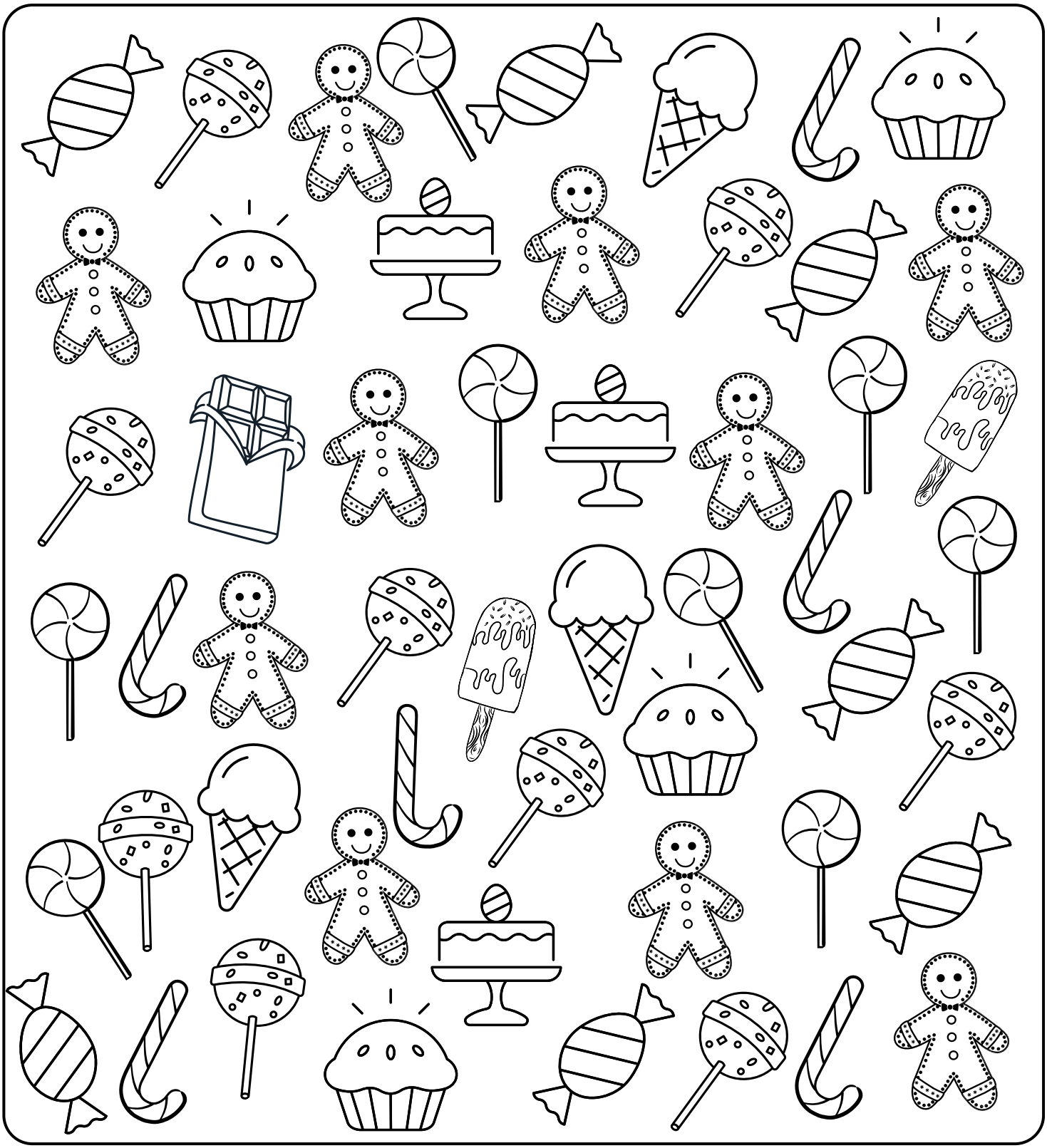

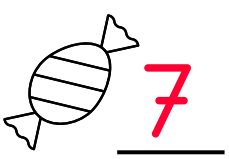
7

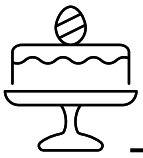
3

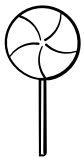
5

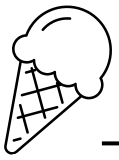
3

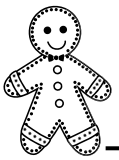
10

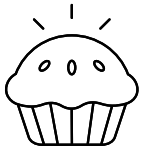
4

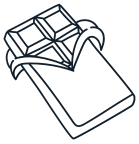
1

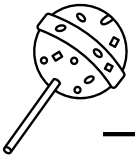
9

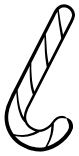
6

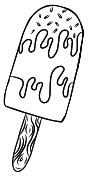
2

5.GÜN

MATEMATİK

▶Aşağıda verilen sayıları yazarak satırı tamamlayalım.

11 11 11

12 12 12

13 13 13

14 14 14

15 15 15

▶Varlıkların sayısının yazılı olduğu kutucuğu işaretleyelim.

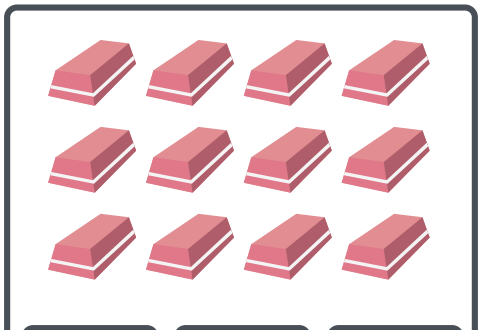

10 | 15 | **12**

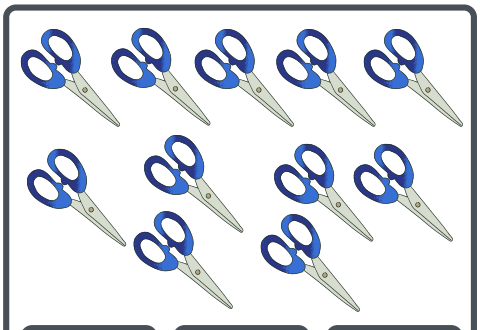

14 | **11** | 13

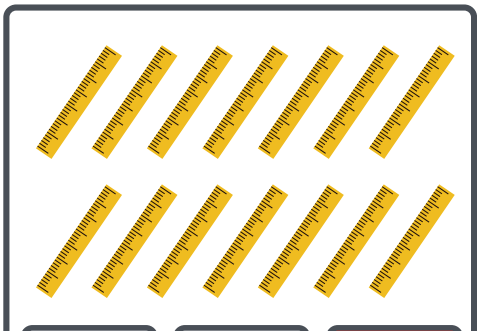

12 | 15 | **14**

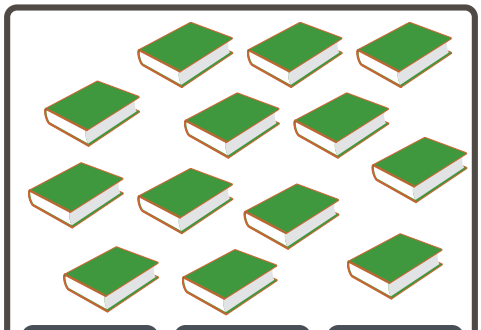

15 | **13** | 11

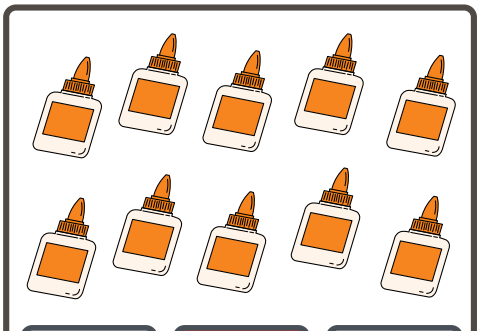

14 | **10** | 13

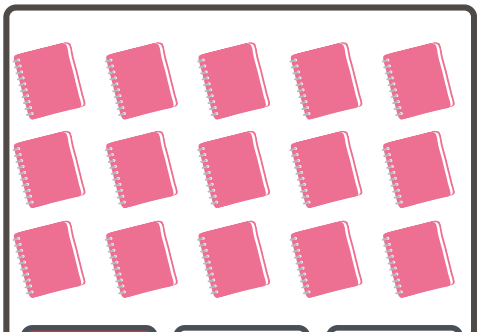

15 | 13 | 14

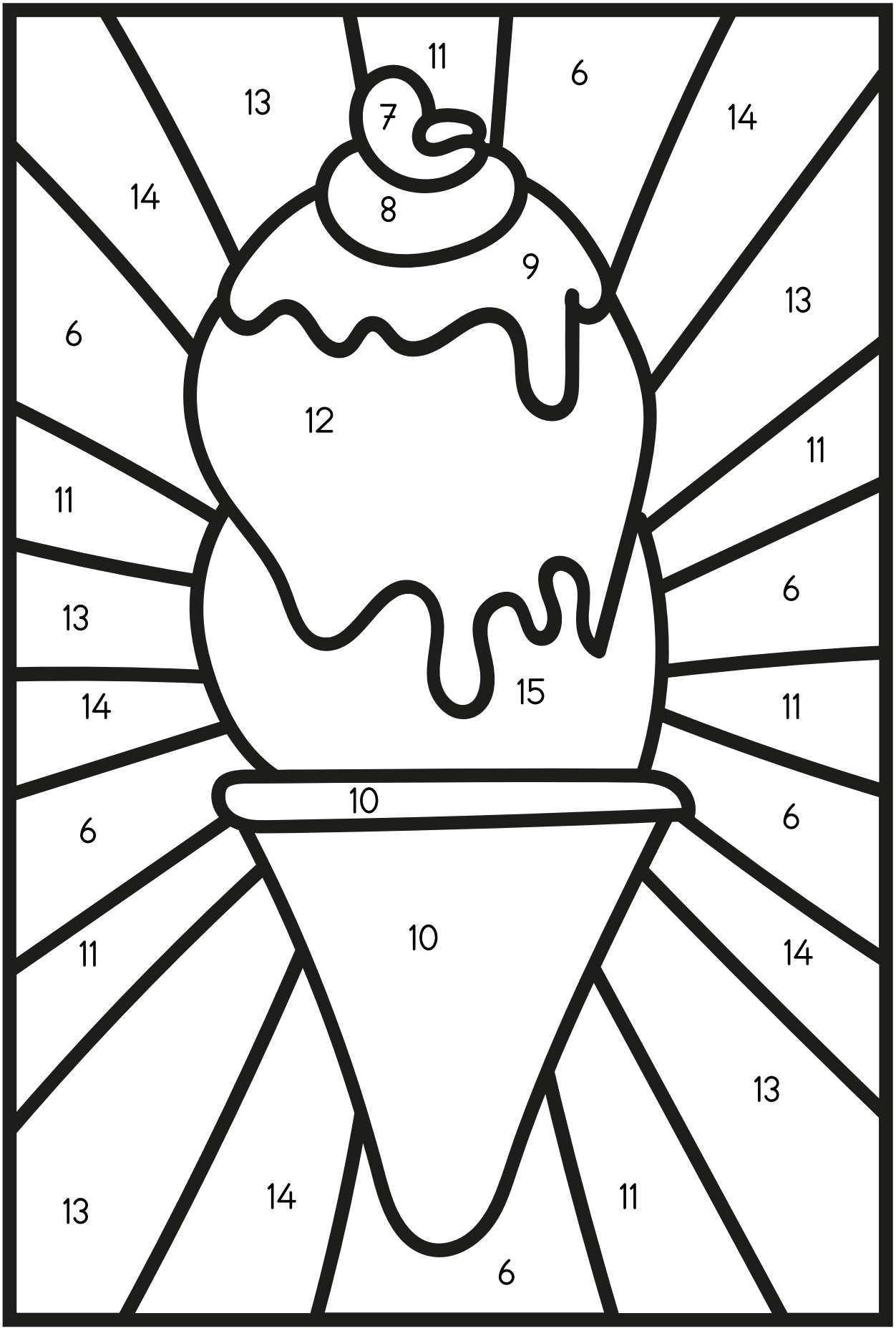

Aşağıda verilen görseli yönergeye göre boyayalım.

6 koyu mavi

7 mor

8 koyu yeşil

9 pembe

10 turuncu

11 yeşil

12 kırmızı

13 kahverengi

14 açık mavi

15 sarı

6.GÜN

MATEMATİK

▶Aşağıda verilen sayıları yazarak satırı tamamlayalım.

16 16 16

17 17 17

18 18 18

19 19 19

20 20 20

▶Varlıkların sayısının yazılı olduğu kutucuğu işaretleyelim.

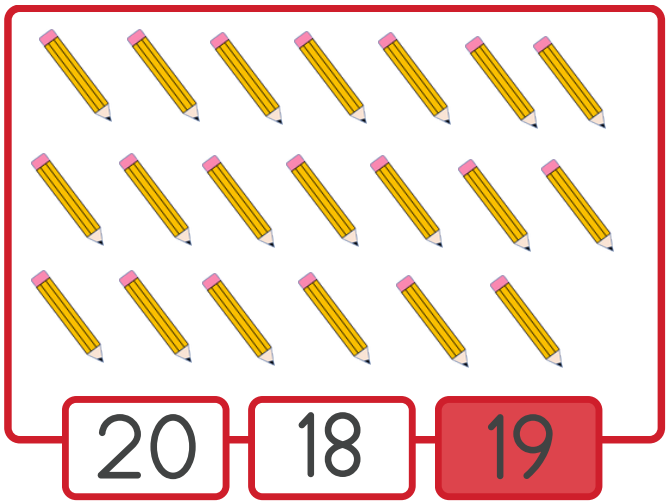

20 | 18 | 19

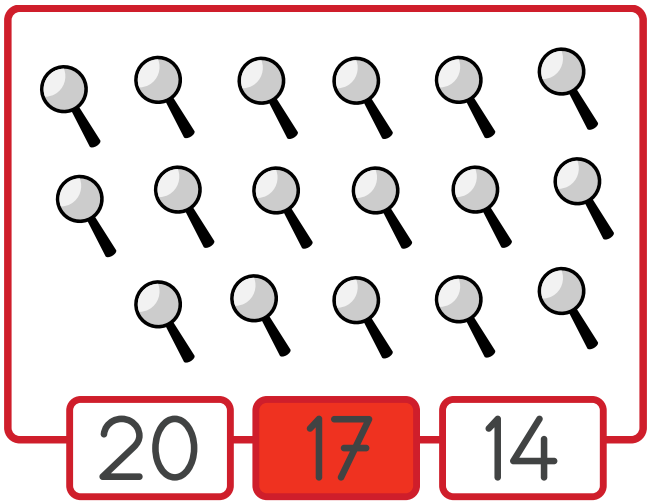

20 | 17 | 14

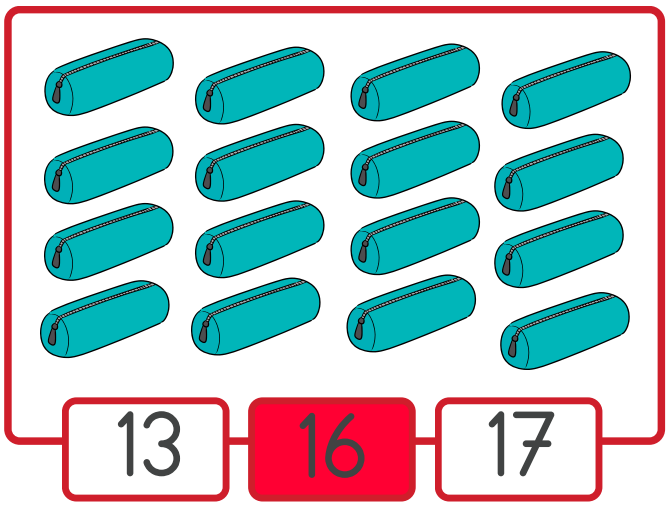

13 | 16 | 17

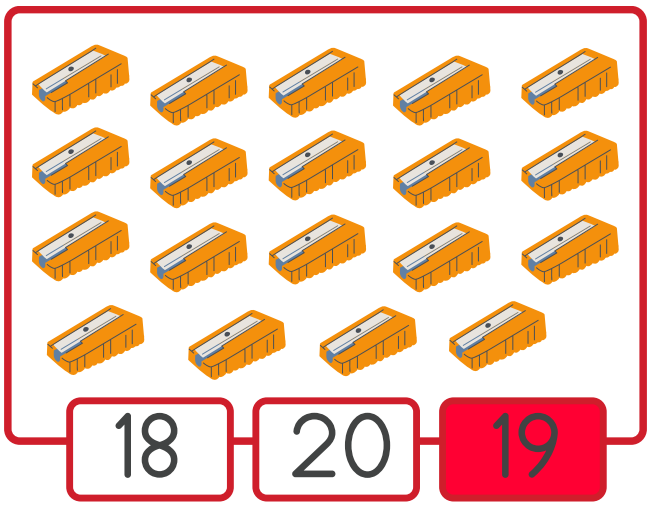

18 | 20 | 19

▶ Aşağıda verilen rakamları istediğimiz renklerle boyayalım. Boyadıktan sonra oluşan harfleri yazalım.

0	0	0	0	0	0	0	0	0	0	0	0	0	0	0	0	0	0	0	0	0	0	0
0	11	11	11	11	0	0	0	13	13	0	0	14	0	0	0	0	0	0	15	15	0	0
0	11	0	0	0	0	0	13	0	0	13	0	14	0	0	0	0	0	15	0	0	15	0
0	11	11	11	11	0	0	13	13	13	13	0	14	0	0	0	0	0	15	0	0	15	0
0	11	0	0	0	0	0	13	0	0	13	0	14	0	0	0	0	0	15	0	0	15	0
0	11	11	11	11	0	0	13	0	0	13	0	14	14	14	14	0	0	0	15	15	0	0
0	0	0	0	0	0	0	0	0	0	0	0	0	0	0	0	0	0	0	0	0	0	0
0	16	0	0	0	16	0	12	12	12	12	12	0	0	17	0	0	17	0	0	10	0	0
0	16	16	0	0	16	0	0	0	12	0	0	0	0	17	0	17	0	0	0	0	0	0
0	16	0	16	0	16	0	0	0	12	0	0	0	0	17	17	0	0	0	0	10	0	0
0	16	0	0	16	16	0	0	0	12	0	0	0	0	17	0	17	0	0	0	10	0	0
0	16	0	0	0	16	0	0	0	12	0	0	0	0	17	0	0	17	0	0	10	0	0
0	0	0	0	0	0	0	0	0	0	0	0	0	0	0	0	0	0	0	0	0	0	0

10 → İ 11 → E 12 → T 13 → A

14 → L 15 → O 16 → N 17 → K

▶ Meyveleri sayalım. Meyvelerin sayısını yazalım.

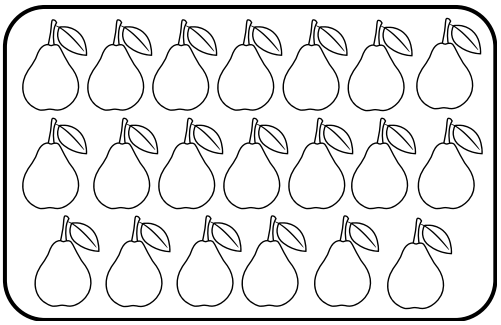

20

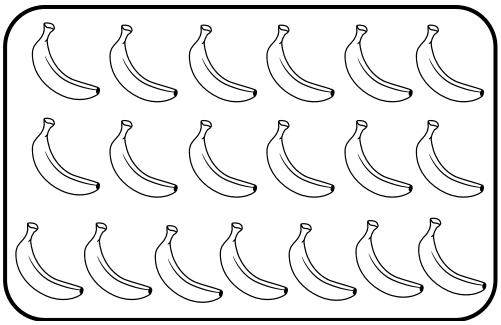

19

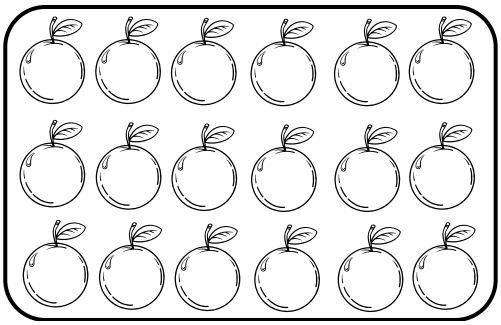

18

▶ Aşağıda verilen yönergeye göre rakamları yazalım.

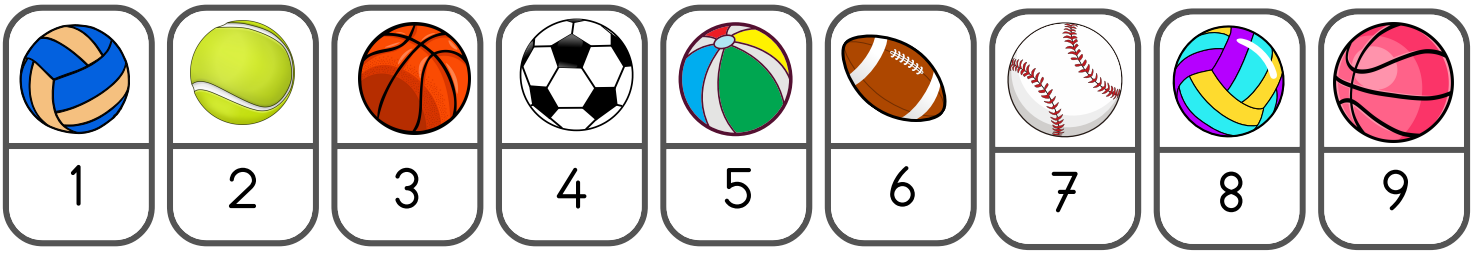

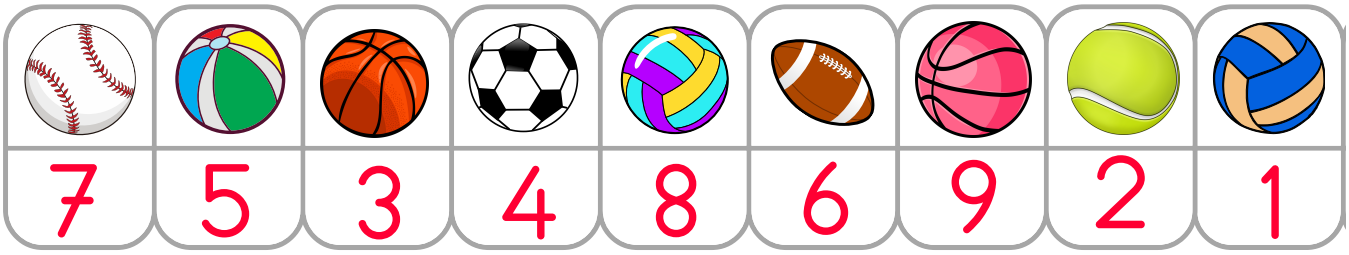

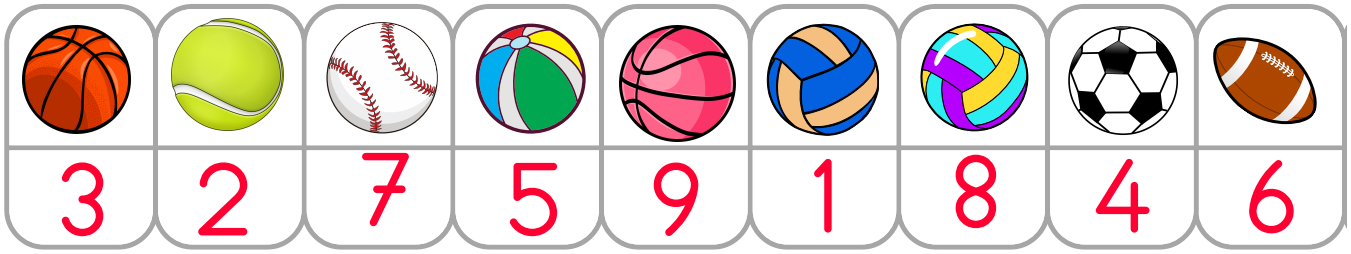

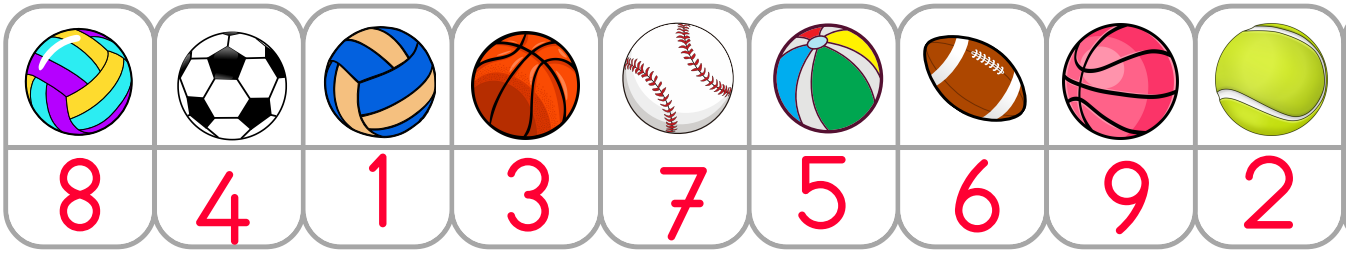

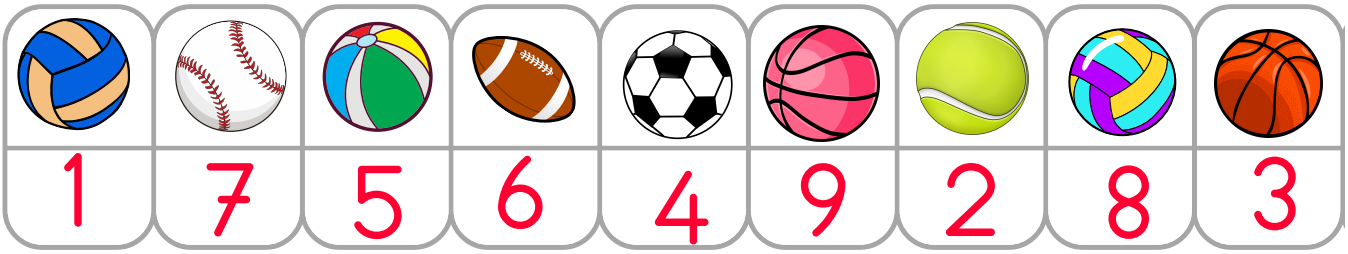

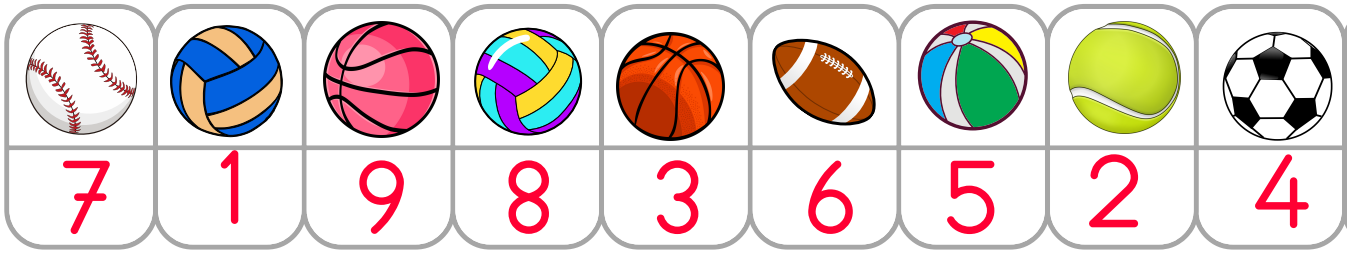

Baştaki çizgi adamların aynısını bularak örnekteki gibi kutucuğunu işaretleyelim.

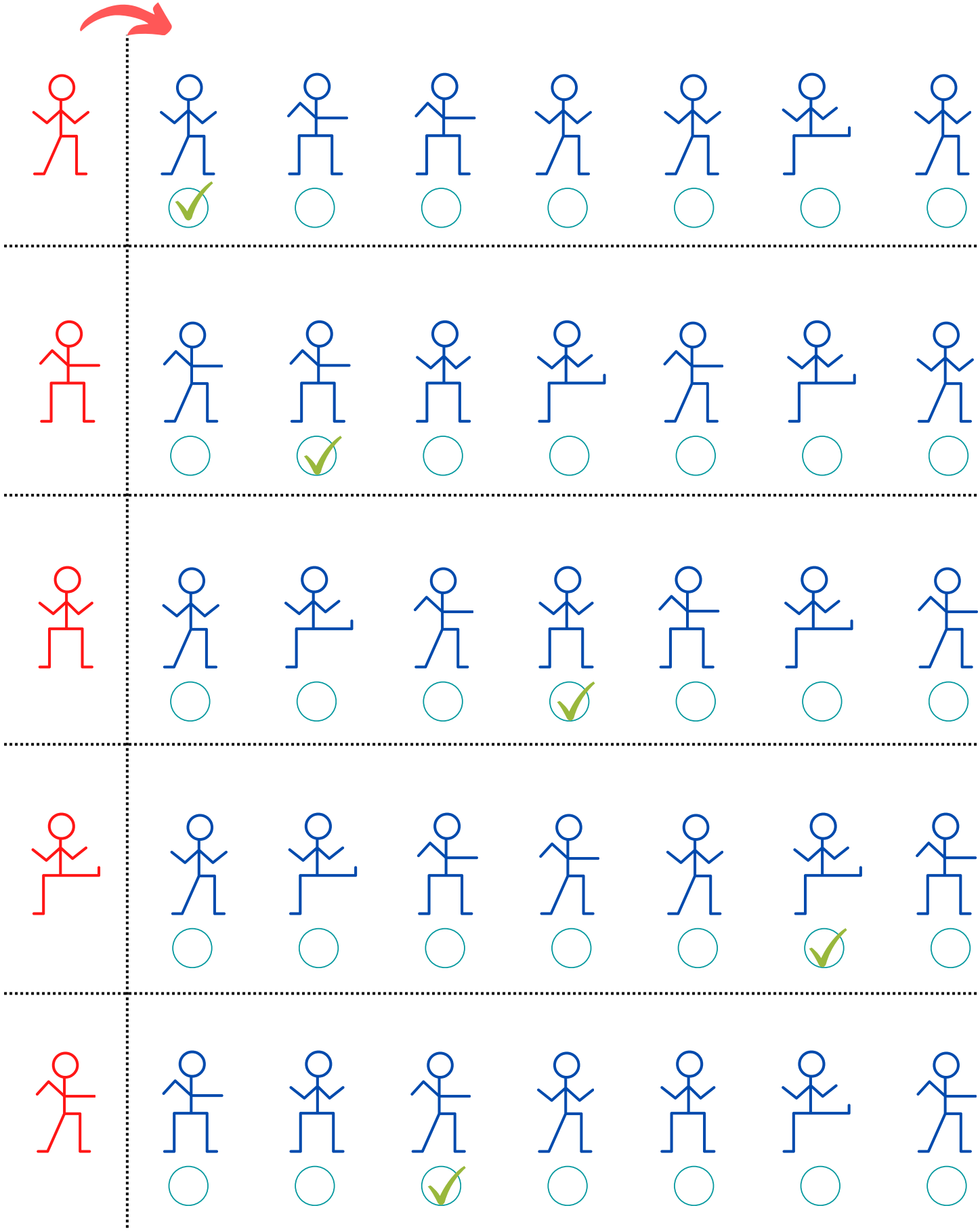